Pictorial circuit diagrams

This worksheet and all related files are licensed under the Creative Commons Attribution License, version 1.0. To view a copy of this license, visit http://creativecommons.org/licenses/by/1.0/, or send a letter to Creative Commons, 559 Nathan Abbott Way, Stanford, California 94305, USA. The terms and conditions of this license allow for free copying, distribution, and/or modification of all licensed works by the general public.

Question 1

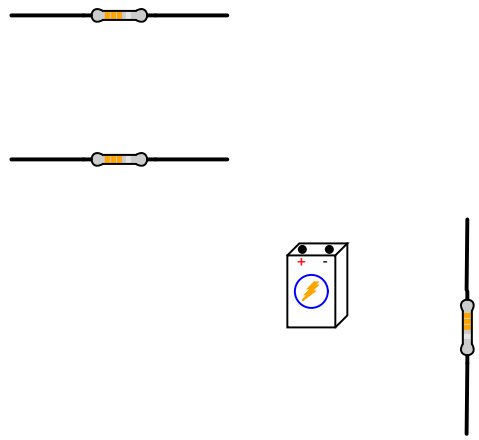

Draw connecting wires that will create a *series* circuit with all the components shown:

Suggestions for Socratic discussion

- Supposing the battery has a voltage of 9 volts, and all resistors are 1 kΩ in resistance value, calculate the voltage dropped by each resistor.
- Supposing the battery has a voltage of 9 volts, and all resistors are 1 kΩ in resistance value, calculate the current passing through each resistor as well as the current passing through the battery.

file i03800

Question 2

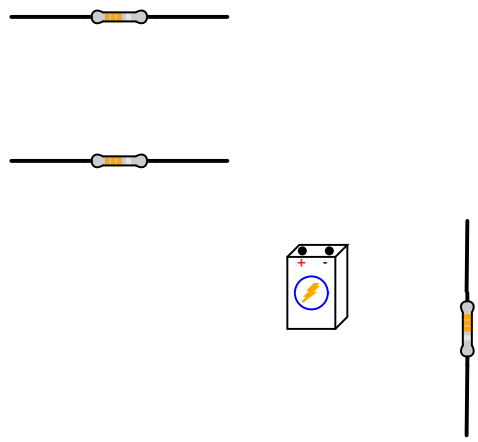

Draw connecting wires that will create a *parallel* circuit with all the components shown:

Suggestions for Socratic discussion

- Supposing the battery has a voltage of 6 volts, and all resistors are 1 kΩ in resistance value, calculate the voltage dropped by each resistor.
- Supposing the battery has a voltage of 6 volts, and all resistors are 1 kΩ in resistance value, calculate the current passing through each resistor as well as the current passing through the battery.

file i03813

Question 3

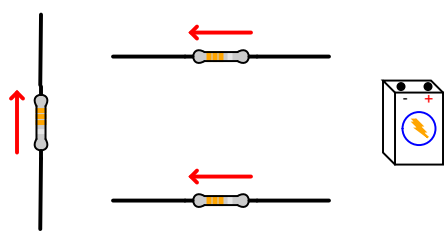

Draw connecting wires that will create a *series* circuit, such that current (conventional flow notation) will follow the directions shown by the arrows near each resistor:

Suggestions for Socratic discussion

- Supposing the battery has a voltage of 12 volts, and all resistors are 1 kΩ in resistance value, calculate the voltage dropped by each resistor.
- Supposing the battery has a voltage of 12 volts, and all resistors are 1 kΩ in resistance value, calculate the current passing through each resistor as well as the current passing through the battery.

file i03801

Question 4

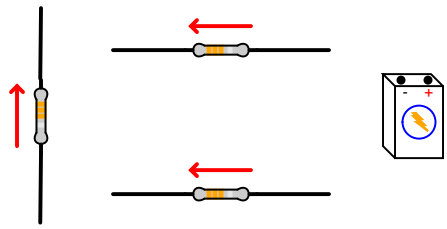

Draw connecting wires that will create a *parallel* circuit, such that current (conventional flow notation) will follow the directions shown by the arrows near each resistor:

Suggestions for Socratic discussion

- Supposing the battery has a voltage of 3 volts, and all resistors are 1 kΩ in resistance value, calculate the voltage dropped by each resistor.
- Supposing the battery has a voltage of 3 volts, and all resistors are 1 kΩ in resistance value, calculate the current passing through each resistor as well as the current passing through the battery.

file i03814

Question 5

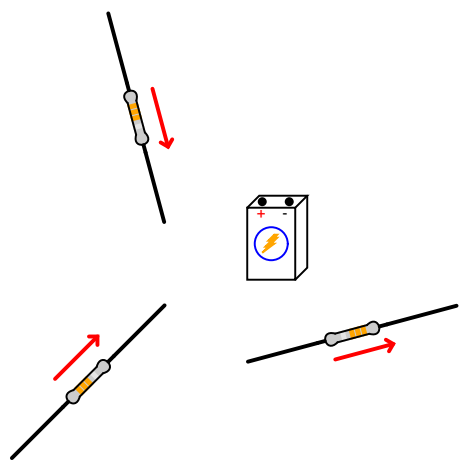

Draw connecting wires that will create a *series* circuit, such that current (conventional flow notation) will follow the directions shown by the arrows near each resistor:

Suggestions for Socratic discussion

- Supposing the battery has a voltage of 4 volts, and all resistors are 1 kΩ in resistance value, calculate the voltage dropped by each resistor.
- Supposing the battery has a voltage of 4 volts, and all resistors are 1 kΩ in resistance value, calculate the current passing through each resistor as well as the current passing through the battery.

file i03802

Question 6

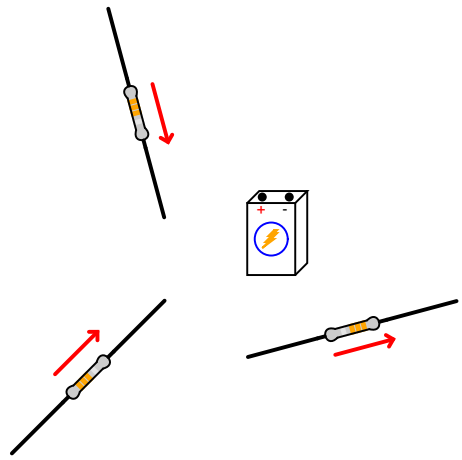

Draw connecting wires that will create a *parallel* circuit, such that current (conventional flow notation) will follow the directions shown by the arrows near each resistor:

Suggestions for Socratic discussion

- Supposing the battery has a voltage of 8 volts, and all resistors are 1 kΩ in resistance value, calculate the voltage dropped by each resistor.
- Supposing the battery has a voltage of 8 volts, and all resistors are 1 kΩ in resistance value, calculate the current passing through each resistor as well as the current passing through the battery.

file i03815

Question 7

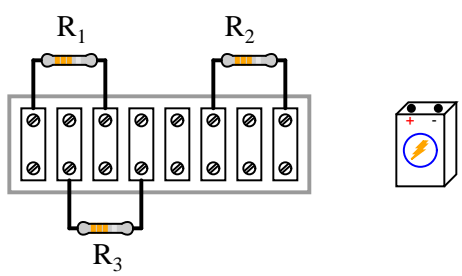

Draw connecting wires that will create a *series* circuit with the three resistors and battery:

Suggestions for Socratic discussion

- Supposing the battery has a voltage of 15 volts, and all resistors are 1 kΩ in resistance value, calculate the voltage dropped by each resistor.
- Supposing the battery has a voltage of 15 volts, and all resistors are 1 kΩ in resistance value, calculate the current passing through each resistor as well as the current passing through the battery.

file i03803

Question 8

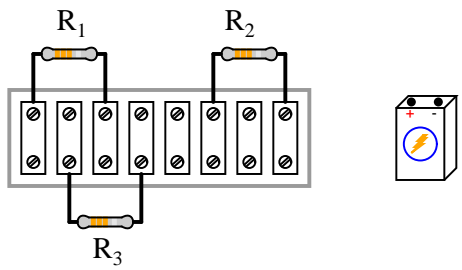

Draw connecting wires that will create a *parallel* circuit with the three resistors and battery:

Suggestions for Socratic discussion

- Supposing the battery has a voltage of 12 volts, and all resistors are 1 kΩ in resistance value, calculate the voltage dropped by each resistor.
- Supposing the battery has a voltage of 12 volts, and all resistors are 1 kΩ in resistance value, calculate the current passing through each resistor as well as the current passing through the battery.

file i03816

Question 9

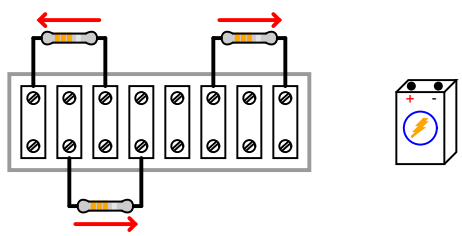

Draw connecting wires that will create a *series* circuit, such that current (conventional flow notation) will follow the directions shown by the arrows near each resistor:

Suggestions for Socratic discussion

- Supposing the battery has a voltage of 10 volts, and all resistors are 1 kΩ in resistance value, calculate the voltage dropped by each resistor.
- Supposing the battery has a voltage of 10 volts, and all resistors are 1 kΩ in resistance value, calculate the current passing through each resistor as well as the current passing through the battery.

file i03804

Question 10

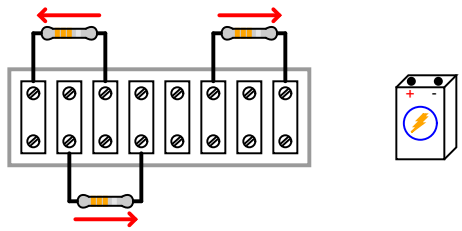

Draw connecting wires that will create a *parallel* circuit, such that current (conventional flow notation) will follow the directions shown by the arrows near each resistor:

Suggestions for Socratic discussion

- Supposing the battery has a voltage of 7 volts, and all resistors are 1 kΩ in resistance value, calculate the voltage dropped by each resistor.
- Supposing the battery has a voltage of 7 volts, and all resistors are 1 kΩ in resistance value, calculate the current passing through each resistor as well as the current passing through the battery.

file i03817

Question 11

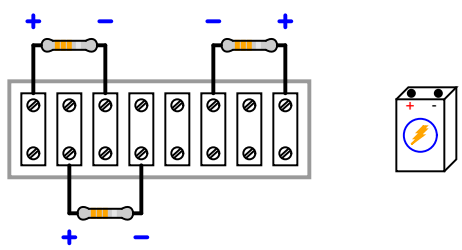

Draw connecting wires that will create a *series* circuit, such that voltage will drop across each resistor in the polarity shown by the (+) and (−) symbols:

Suggestions for Socratic discussion

- Supposing the battery has a voltage of 1.5 volts, and all resistors are 1 kΩ in resistance value, calculate the voltage dropped by each resistor.
- Supposing the battery has a voltage of 1.5 volts, and all resistors are 1 kΩ in resistance value, calculate the current passing through each resistor as well as the current passing through the battery.

file i03805

Question 12

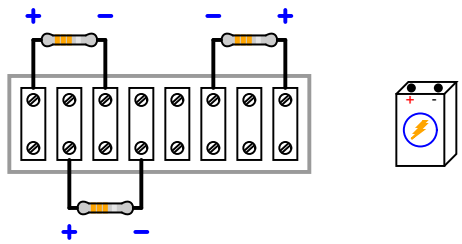

Draw connecting wires that will create a *parallel* circuit, such that voltage will drop across each resistor in the polarity shown by the (+) and (−) symbols:

Suggestions for Socratic discussion

- Supposing the battery has a voltage of 1.5 volts, and all resistors are 1 kΩ in resistance value, calculate the voltage dropped by each resistor.
- Supposing the battery has a voltage of 1.5 volts, and all resistors are 1 kΩ in resistance value, calculate the current passing through each resistor as well as the current passing through the battery.

file i03818

Question 13

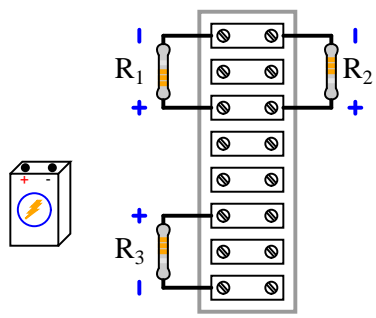

Resistors R_1 and R_2 are connected in parallel by virtue of being attached to the same two terminals on the terminal strip. Draw connecting wires that will create a *series* circuit between the parallel R_1/R_2 pair and the lone resistor R_3, such that voltage will drop across each resistor in the polarity shown by the (+) and (−) symbols:

Suggestions for Socratic discussion

- Supposing the battery has a voltage of 11 volts, and all resistors are 1 kΩ in resistance value, calculate the voltage dropped by each resistor.
- Supposing the battery has a voltage of 11 volts, and all resistors are 1 kΩ in resistance value, calculate the current passing through each resistor as well as the current passing through the battery.

file i03806

Question 14

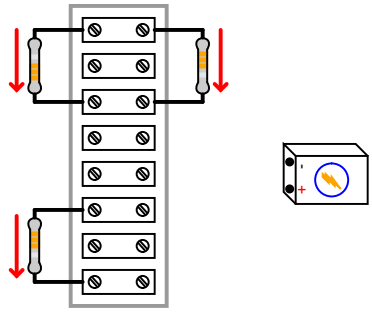

Draw connecting wires that will create a *parallel* circuit between all three resistors, such that current (conventional flow notation) will go through each resistor as shown by the arrows:

Suggestions for Socratic discussion

- Supposing the battery has a voltage of 14 volts, and all resistors are 1 kΩ in resistance value, calculate the voltage dropped by each resistor.
- Supposing the battery has a voltage of 14 volts, and all resistors are 1 kΩ in resistance value, calculate the current passing through each resistor as well as the current passing through the battery.

file i03807

Question 15

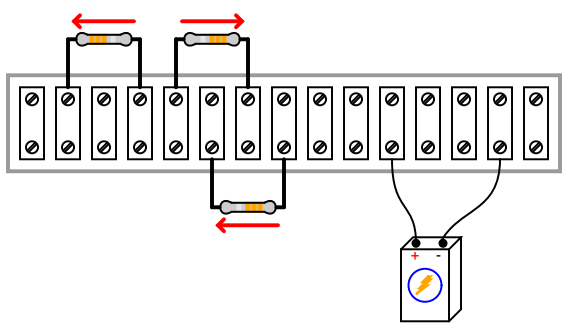

Draw connecting wires that will create a *series* circuit between all three resistors, such that current (conventional flow notation) will go through each resistor as shown by the arrows:

Suggestions for Socratic discussion

- Supposing the battery has a voltage of 18 volts, and all resistors are 1 kΩ in resistance value, calculate the voltage dropped by each resistor.
- Supposing the battery has a voltage of 18 volts, and all resistors are 1 kΩ in resistance value, calculate the current passing through each resistor as well as the current passing through the battery.

file i03819

Question 16

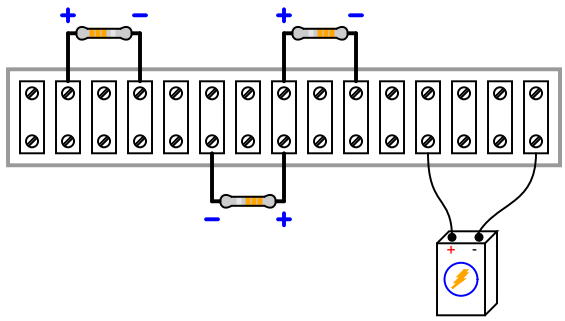

Draw connecting wires that will create a *parallel* circuit, such that voltage will drop across each resistor in the polarity shown by the (+) and (−) symbols:

Suggestions for Socratic discussion

- Supposing the battery has a voltage of 2 volts, and all resistors are 1 kΩ in resistance value, calculate the voltage dropped by each resistor.
- Supposing the battery has a voltage of 2 volts, and all resistors are 1 kΩ in resistance value, calculate the current passing through each resistor as well as the current passing through the battery.

file i03820

Question 17

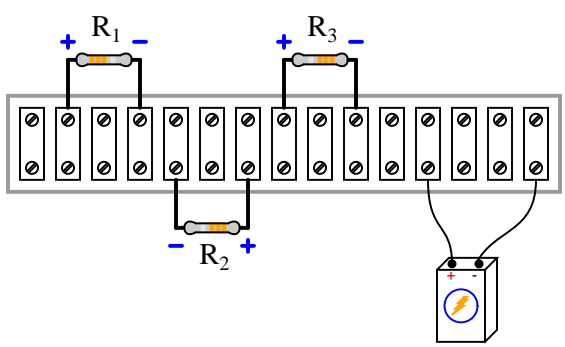

Draw connecting wires that will create a *series-parallel* circuit, such that the voltage dropped across R_1 will be twice as much as the voltage dropped across R_2 or R_3. Make sure each resistor drops voltage in the polarity shown by the (+) and (−) symbols:

- Supposing the battery has a voltage of 12 volts, and all resistors are 1 kΩ in resistance value, calculate the voltage dropped by each resistor.
- Supposing the battery has a voltage of 12 volts, and all resistors are 1 kΩ in resistance value, calculate the current passing through each resistor as well as the current passing through the battery.

file i03561

Question 18

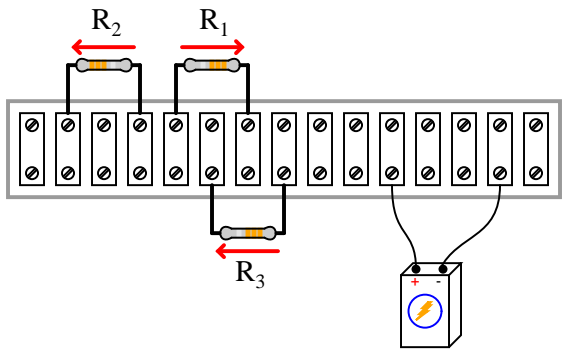

Draw connecting wires that will create a *series-parallel* circuit, such that the voltage dropped across R_1 will be twice as much as the voltage dropped across R_2 or R_3. Make sure each resistor passes current (conventional flow notation) in the directions as shown by the arrows:

- Supposing the battery has a voltage of 18 volts, and all resistors are 1 kΩ in resistance value, calculate the voltage dropped by each resistor.
- Supposing the battery has a voltage of 18 volts, and all resistors are 1 kΩ in resistance value, calculate the current passing through each resistor as well as the current passing through the battery.

file i03562

Question 19

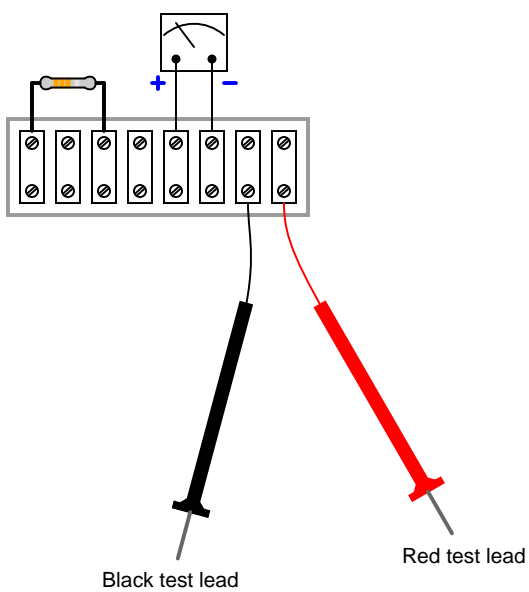

Suppose we needed to connect a resistor in series with a sensitive analog meter movement to range that meter for a certain maximum voltage, and we were going to make all connections using a terminal strip. Draw connecting wires that will create a *series* circuit between the meter and the resistor, such that polarity of the applied voltage will be correct for the meter with the red test lead being positive and the black test lead being negative:

file i03808

Question 20

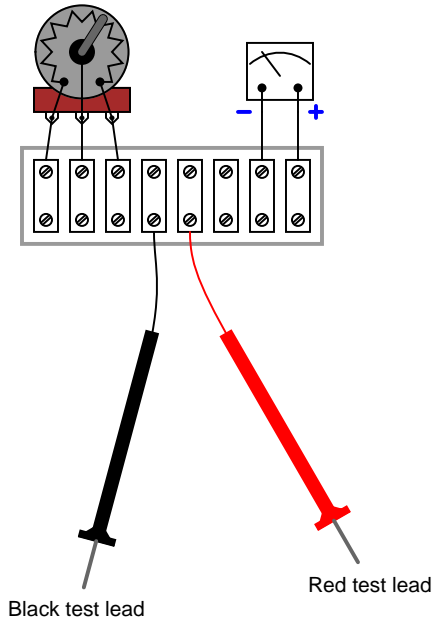

Suppose we needed to connect a variable resistor in series with a sensitive analog meter movement to range that meter for a certain maximum voltage, and we were going to make all connections using a terminal strip. Draw connecting wires that will create a *series* circuit between the meter and two terminals of the potentiometer, such that polarity of the applied voltage will be correct for the meter with the red test lead being positive and the black test lead being negative:

file i03809

Question 21

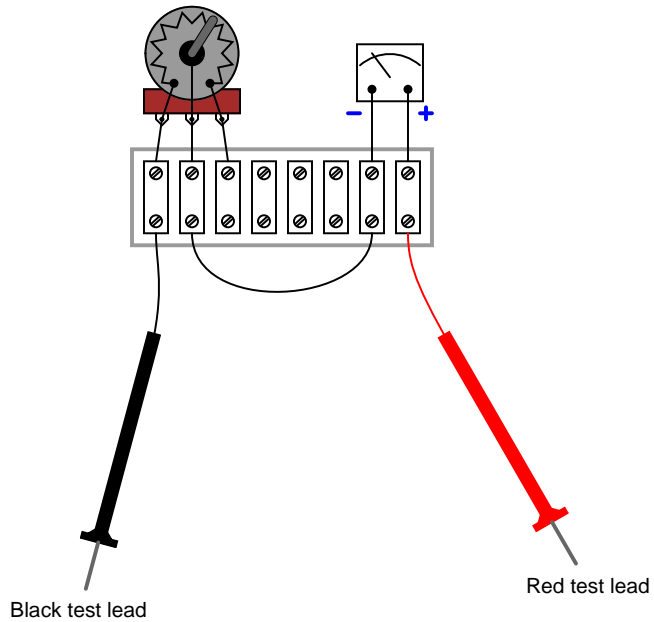

Determine whether moving the potentiometer knob *clockwise* will increase or decrease the sensitivity of this analog voltmeter:

Suggestions for Socratic discussion

- Which way would we need to turn the potentiometer in order to make the voltmeter have a higher range (i.e. full-scale deflection represents a greater measured voltage value than before)

  file i03810

Question 22

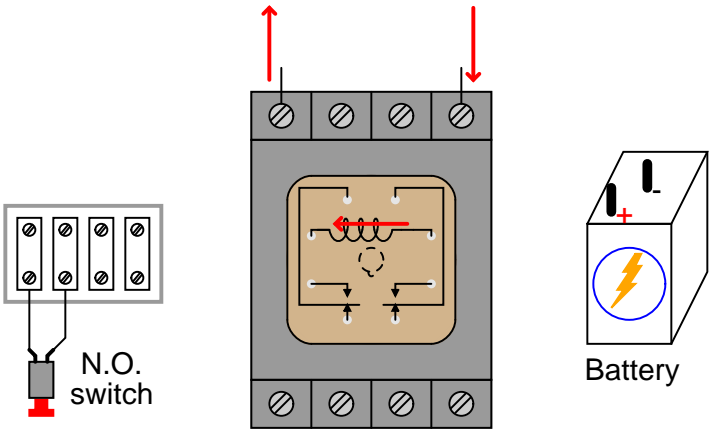

Sketch connecting wires such that the relay will energize when the normally-open (NO) pushbutton switch is pressed. Be sure to wire the relay in such a way that current (conventional flow) follows the directions indicated by the arrows:

file i03830

Question 23

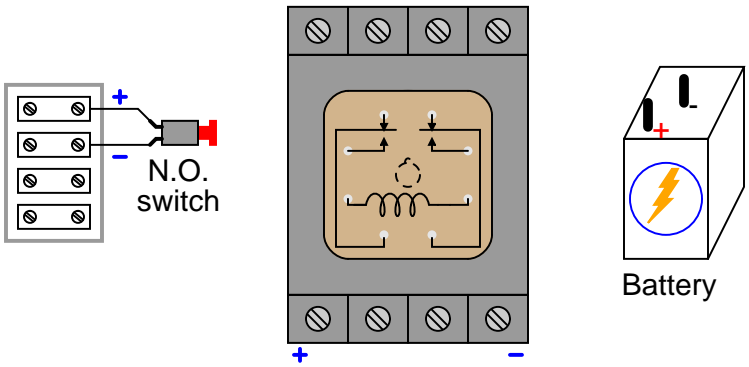

Sketch connecting wires such that the relay will energize when the normally-open (NO) pushbutton switch is pressed. Be sure to wire the relay in such a way that voltage will appear in the polarities shown by the (+) and (−) marks:

file i03831

Question 24

Sketch connecting wires such that the relay will energize and turn on the lamp when the normally-open (NO) pushbutton switch is pressed. Use the following schematic diagram as a guide:

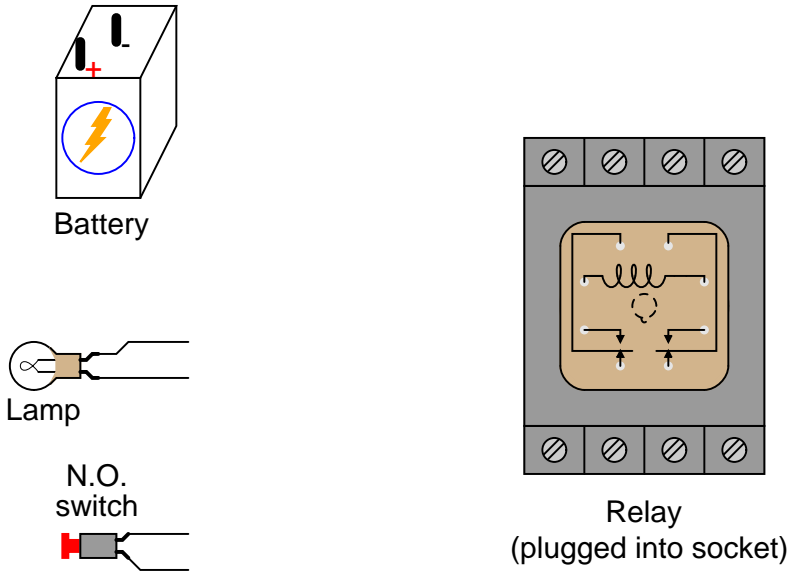

Schematic diagram

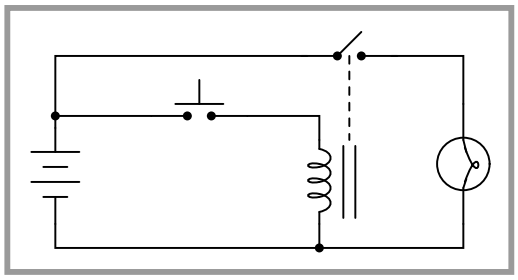

Note how the relay coil and lamp are separate (parallel) branches in this circuit. The pushbutton switch *only* carries coil current, while the relay's switch contact *only* carries lamp current.

Suggestions for Socratic discussion

- Suppose the battery is rated at 12 volts, the lamp has a "hot" filament resistance of 3.2 ohms, and the relay coil has a wire resistance of 240 ohms. Calculate the amount of current carried by the switch when it is pressed.

  file i03835

Question 25

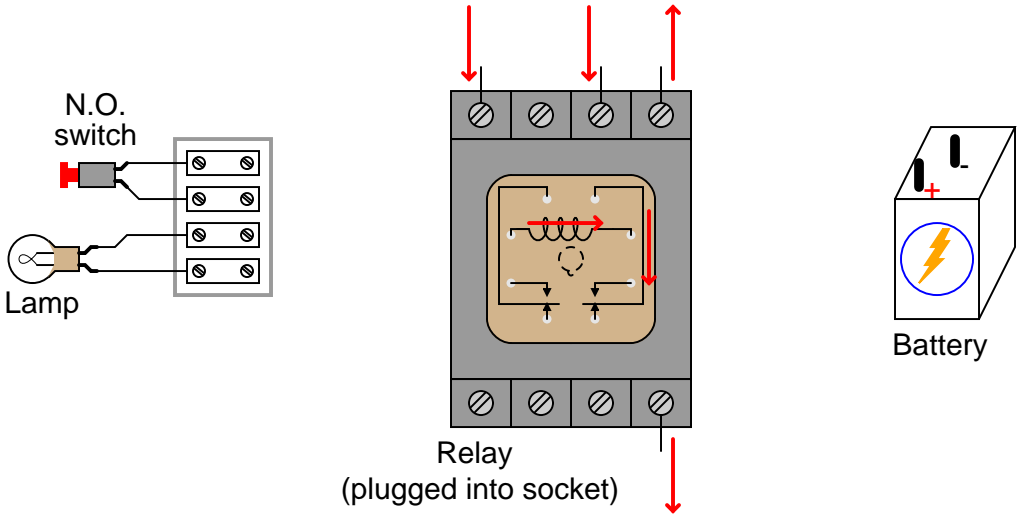

Sketch connecting wires such that the relay will energize and turn on the lamp when the normally-open (NO) pushbutton switch is pressed. Be sure to wire the relay in such a way that current (conventional flow) follows the directions indicated by the arrows, and that the switch only carries relay coil current (no lamp current in addition to coil current):

file i03829

Question 26

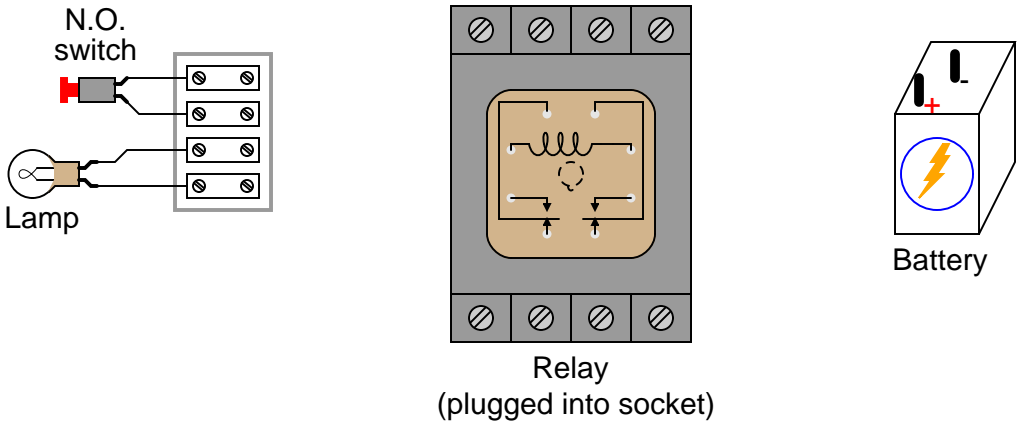

Sketch connecting wires such that the relay will energize and turn the lamp *off* when the normally-open (NO) pushbutton switch is pressed (i.e. the lamp should be *on* when the pushbutton switch is not being pressed). Be sure to wire the relay in such a way that current (conventional flow) follows the directions indicated by the arrows, and that the switch only carries relay coil current (no lamp current in addition to coil current):

file i03832

Question 27

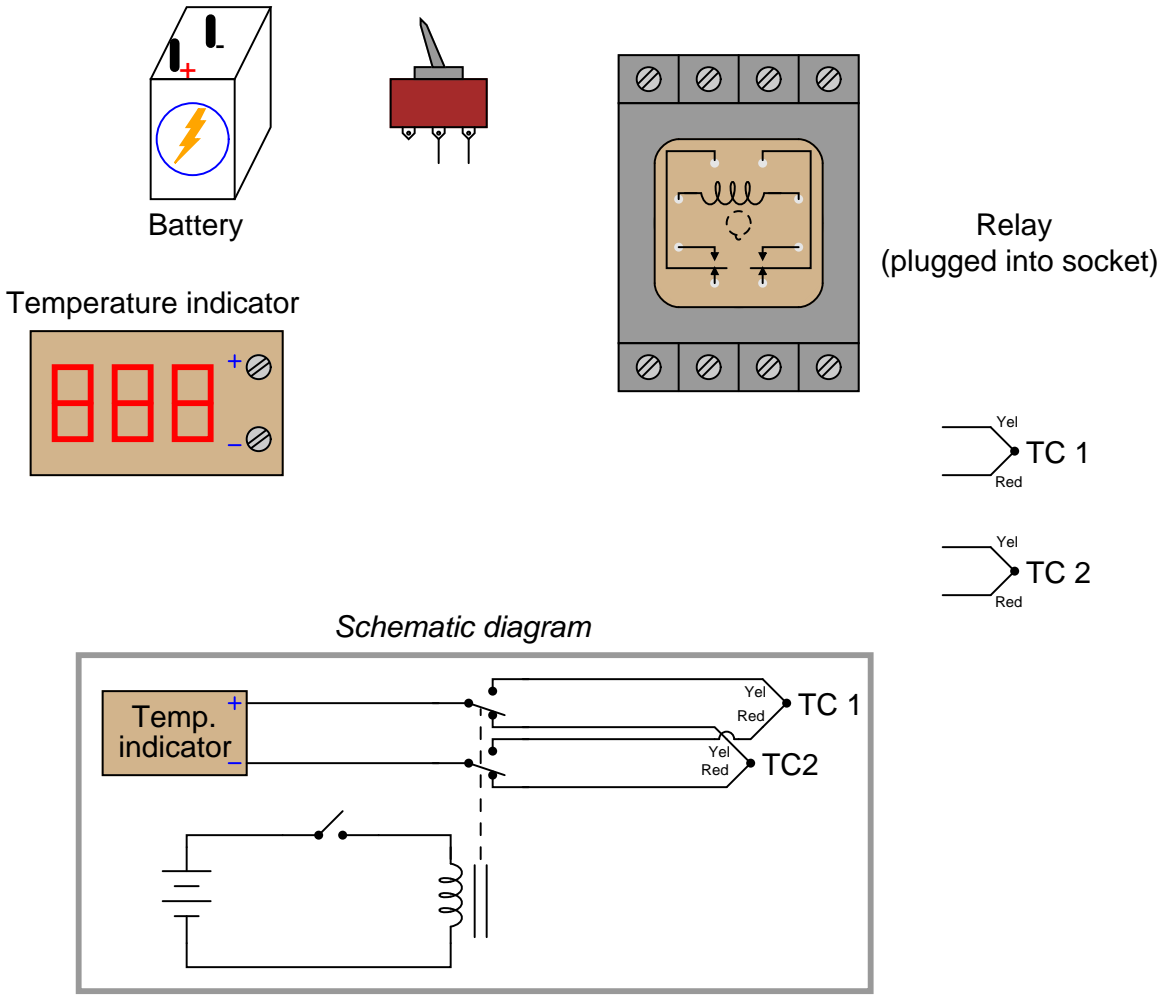

Sketch connecting wires such that the relay will select one of two different thermocouples to send millivoltage signals to a temperature indicator. Use the following schematic diagram as a guide:

file i04588

Question 28

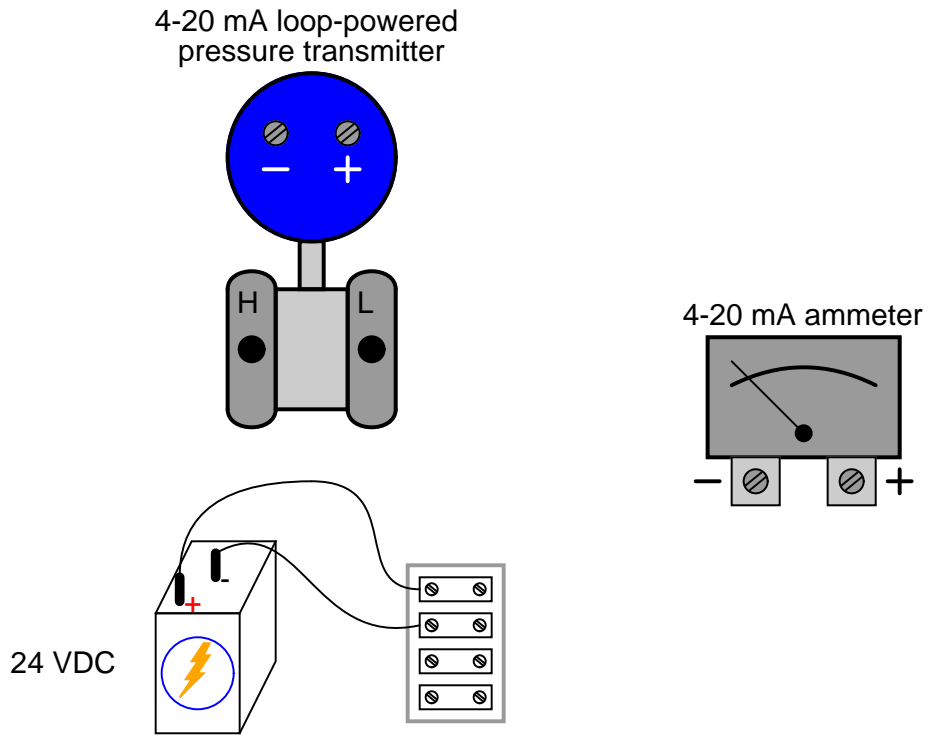

Draw connecting wires that will create a *series* circuit, such that the loop-powered pressure transmitter will drive the ammeter to indicate pressure:

file i03812

Question 29

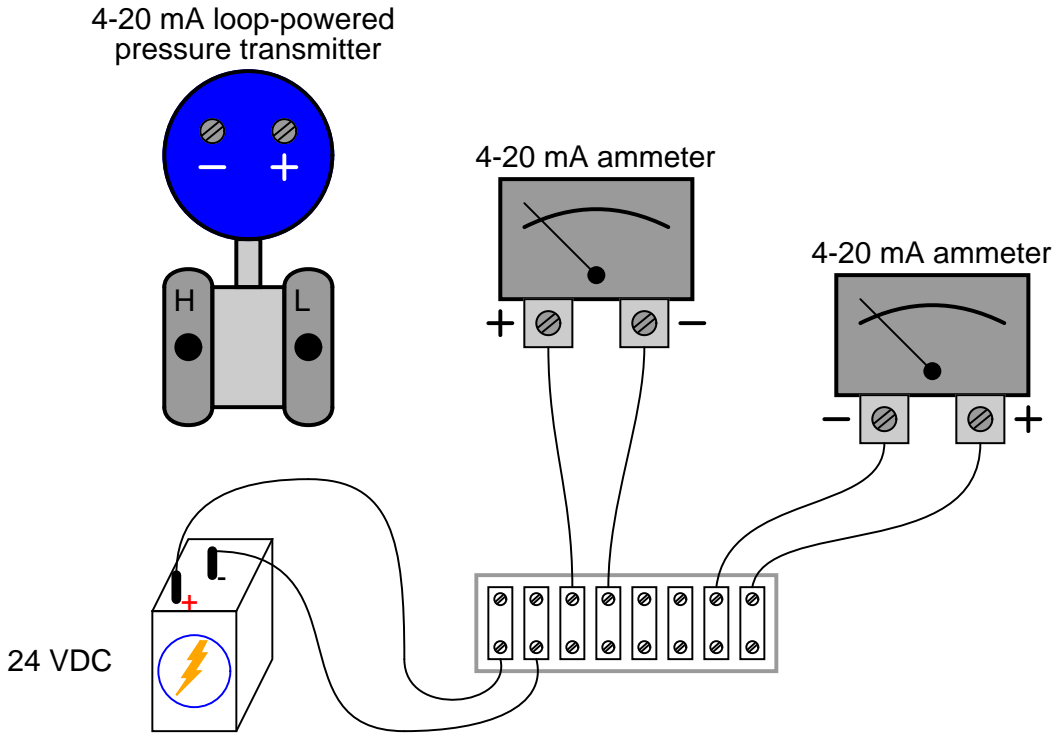

Draw connecting wires that will create a *series* circuit, such that the loop-powered pressure transmitter will drive both ammeters to indicate pressure:

file i03821

Question 30

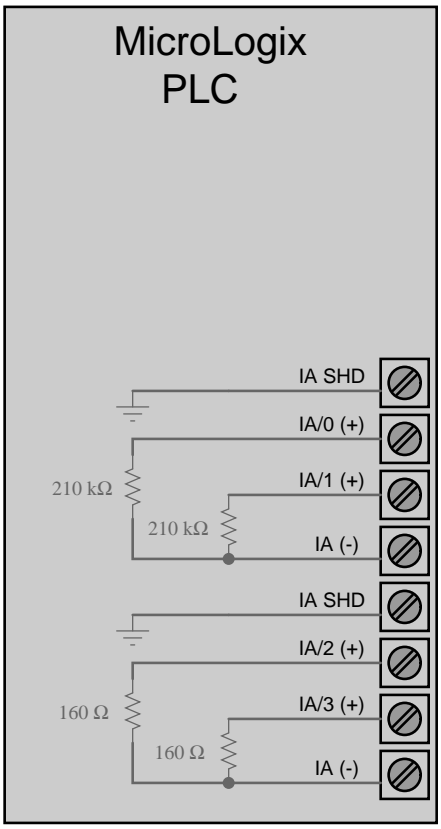

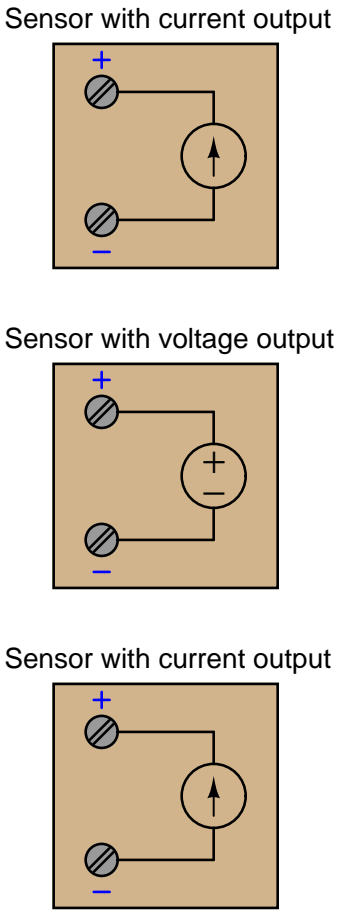

Some models of the "MicroLogix" series of programmable logic controller (PLC) manufactured by Allen-Bradley come equipped with analog inputs, designed to receive either voltage or current signals from analog sensors. Examine the internal resistances of the analog inputs (IA/0, IA/1, IA/2, and IA/3) to determine which are designed to input voltage signals and which are designed to input current signals.

Hint: think in terms of the input resistances of *voltmeters* and *ammeters*. Which of these test instrument types are known for having very large input resistance values? Which of these test instrument types are known for having very small input resistance values?

Assuming the three sensors shown all have internal power sources (no need for an external DC power supply to make them output their respective signals), draw connecting wires between these sensors and the appropriate inputs on the PLC.

file i03811

Question 31

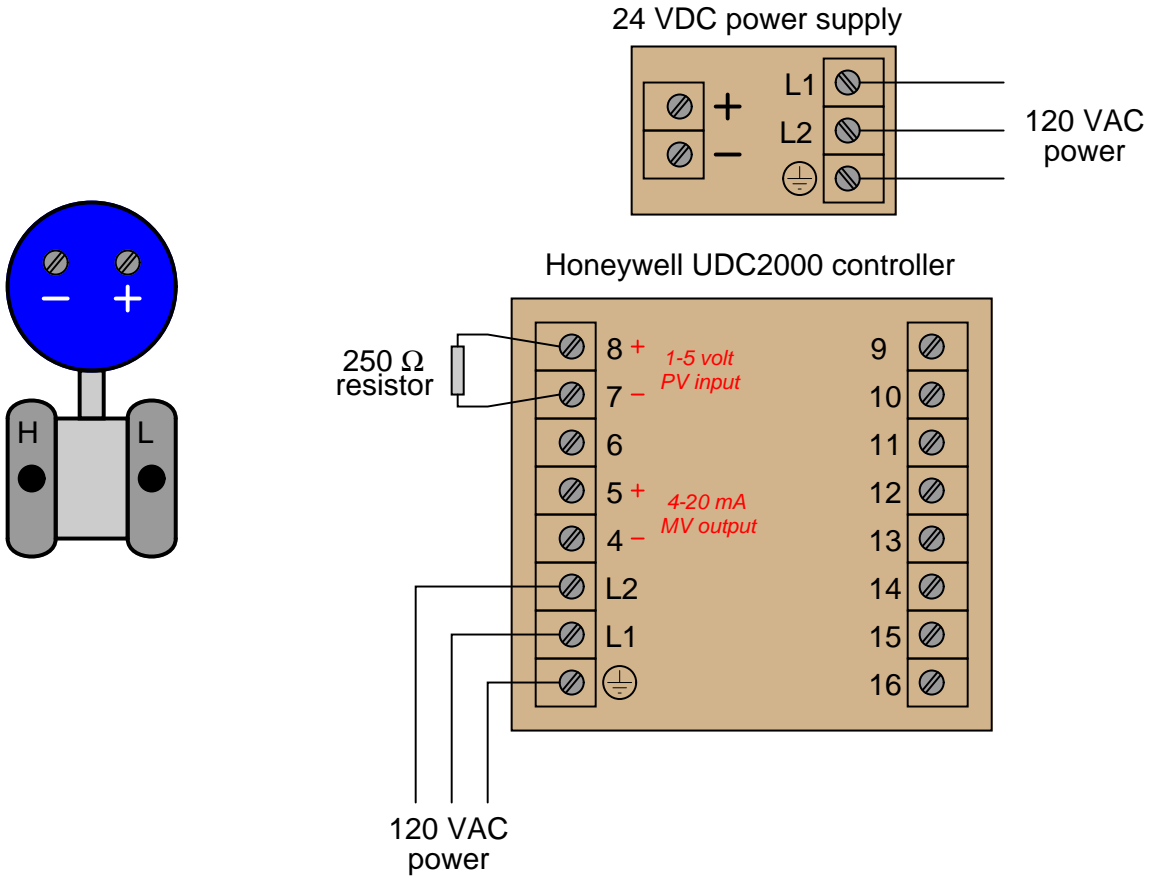

Draw connecting wires between the 4-20 mA loop-powered pressure transmitter, the 24 VDC power supply, and the "PV input" of the Honeywell controller so that the controller registers the measured pressure as its process variable (PV):

file i03833

Question 32

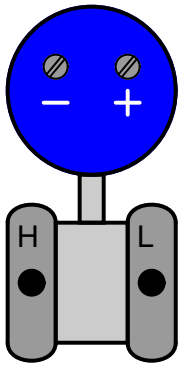

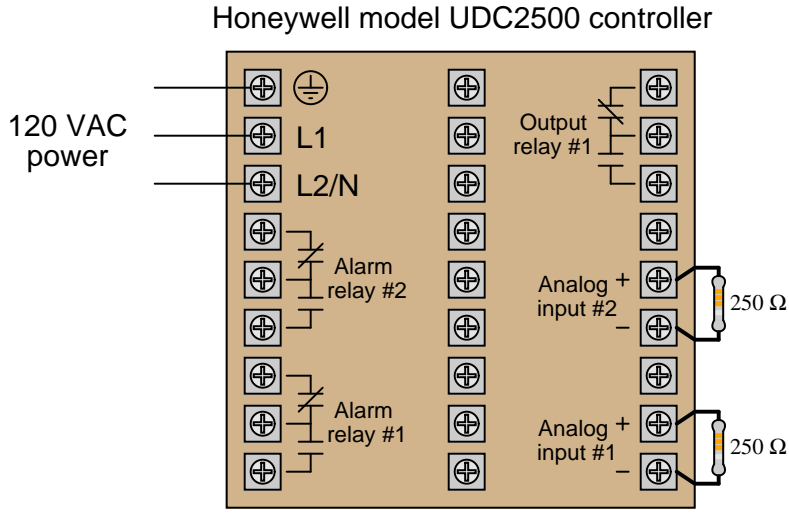

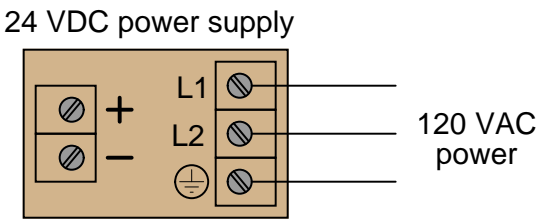

Draw connecting wires between the 4-20 mA loop-powered pressure transmitter, the 24 VDC power supply, and "Analog input #1" of the Honeywell UDC2500 controller so that the controller registers the measured pressure as its process variable (PV):

file i01118

Question 33

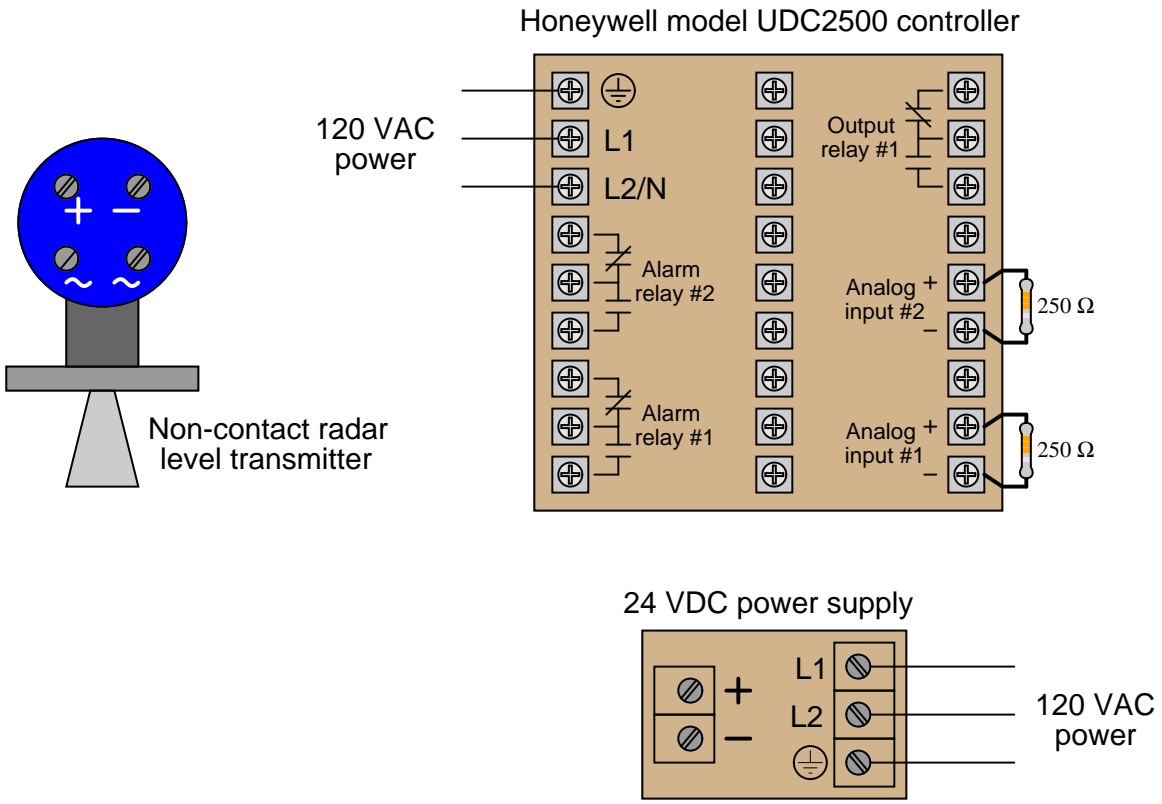

Draw connecting wires between the 4-20 mA *self-powered* (4-wire) level transmitter, the 24 VDC power supply, and "Analog input #1" of the Honeywell UDC2500 controller so that the controller registers the measured level as its process variable (PV). Assume the 4-wire transmitter's analog output is the *sourcing* type:

file i01119

Question 34

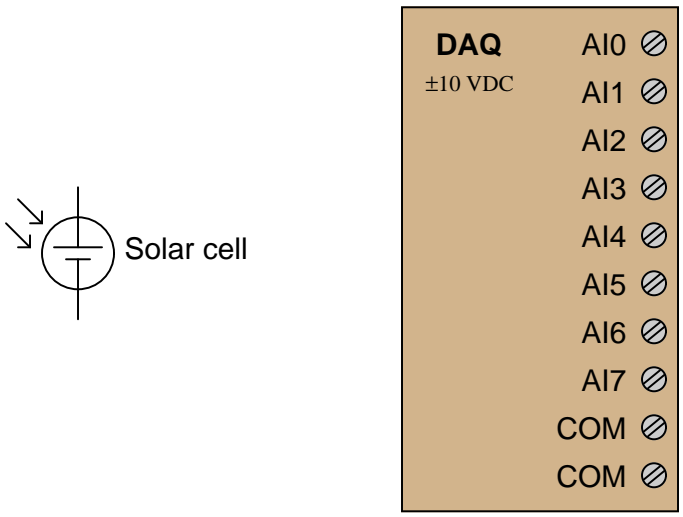

Sketch connecting wires to allow this data acquisition unit (DAQ) to sense the voltage produced by the solar cell, on input channel #2:

Your circuit should be wired in such a way that greater light intensity falling on the cell produces a more *positive* signal measured by the DAQ.

file i04581

Question 35

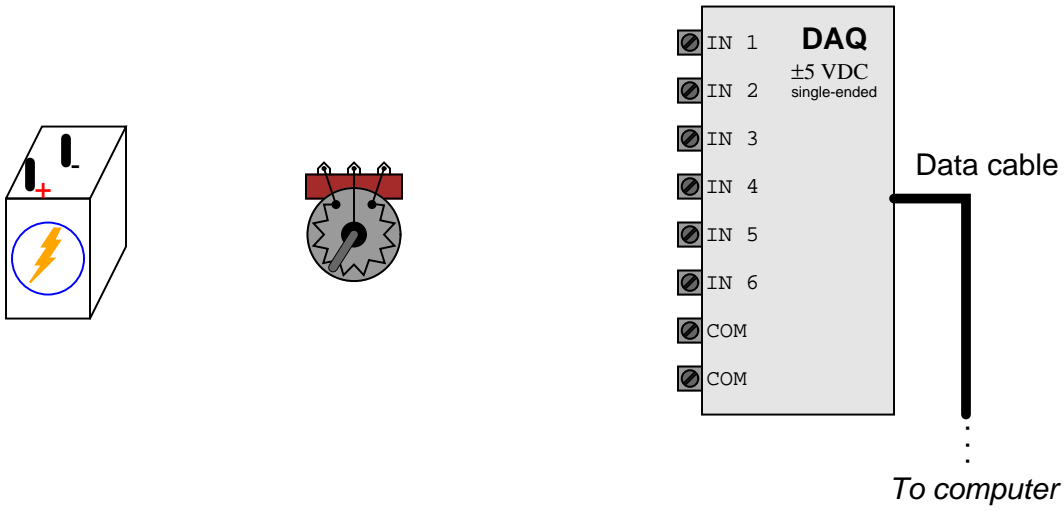

Sketch connecting wires so that this DAQ unit will register an increasing positive voltage on channel 2 as the potentiometer shaft is turned *clockwise*:

file i02124

Question 36

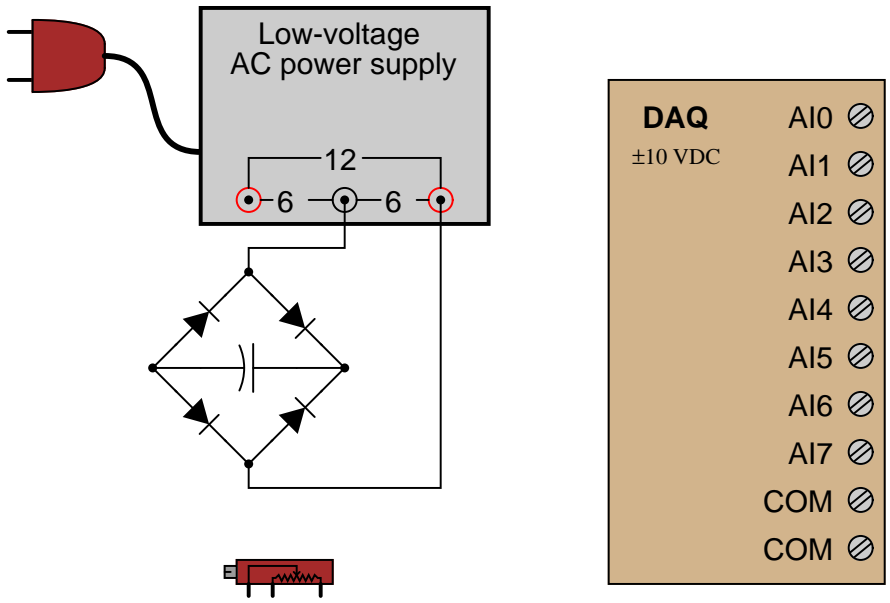

Sketch connecting wires so that this DAQ unit will register an increasing positive voltage on channel 5 as the potentiometer wiper moves to the *left*:

file i02126

Question 37

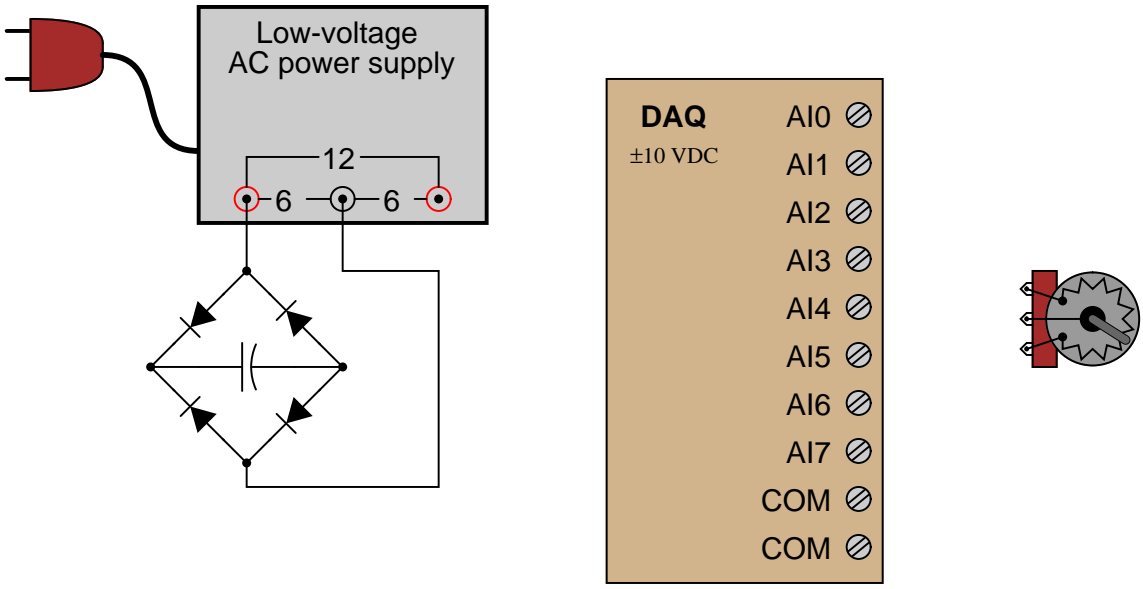

Sketch connecting wires so that this DAQ unit will register an increasing negative voltage on channel 1 as the potentiometer shaft is turned *clockwise*:

file i02127

Question 38

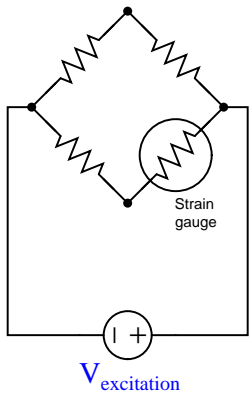

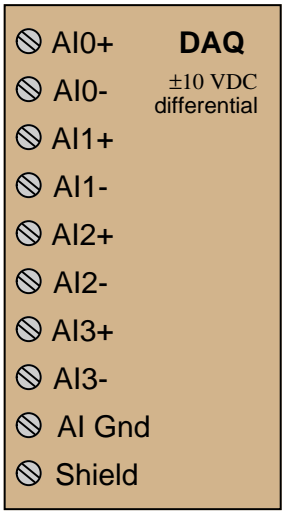

Determine how to connect this DAQ unit to measure the output voltage of the Wheatstone bridge in such a way that an increasing compression on the strain gauge causes a *positive* indication at channel 3 of the DAQ, and that the same DAQ channel will register zero when the strain gauge is at rest:

file i02121

Question 39

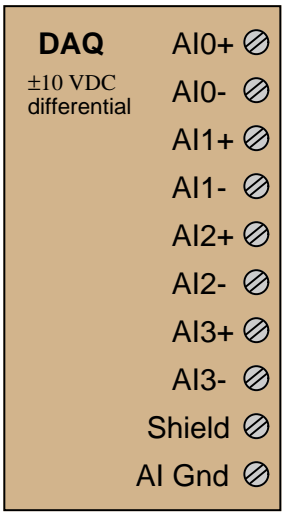

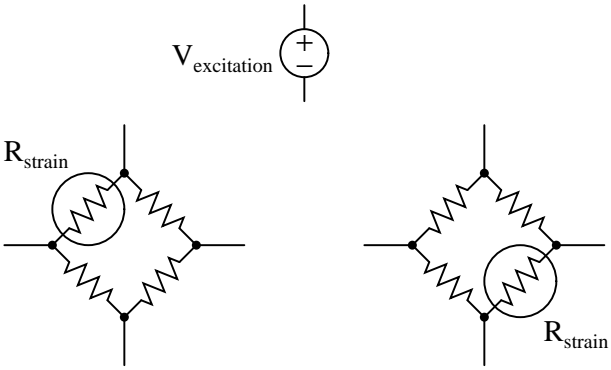

Sketch connecting wires to allow this data acquisition unit (DAQ) to sense strain using quarter-bridge strain gauge circuits on input channels #0 and #3, such that increasing tension on the strain gauge (increasing gauge resistance) generates a more *positive* signal voltage on each channel:

file i04585

Question 40

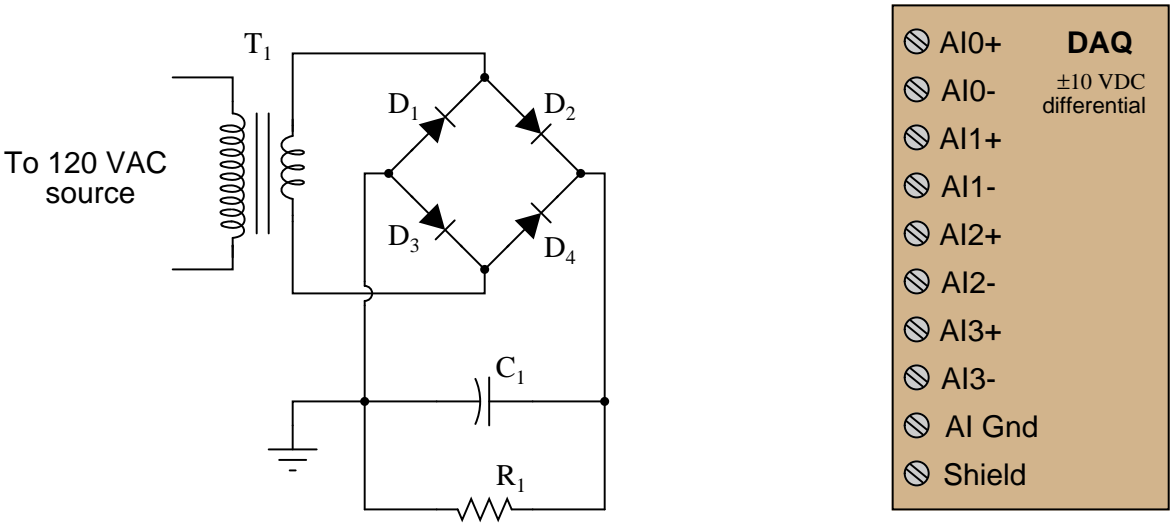

Suppose we wished to use this DAQ unit to measure the *peak inverse voltage* across diode D_3 during operation of the power supply circuit. Identify how we should connect channel 1 of the DAQ to do this, assuming we want the DAQ to register a *positive* value at the moment in time of the diode's peak inverse voltage:

file i02120

Question 41

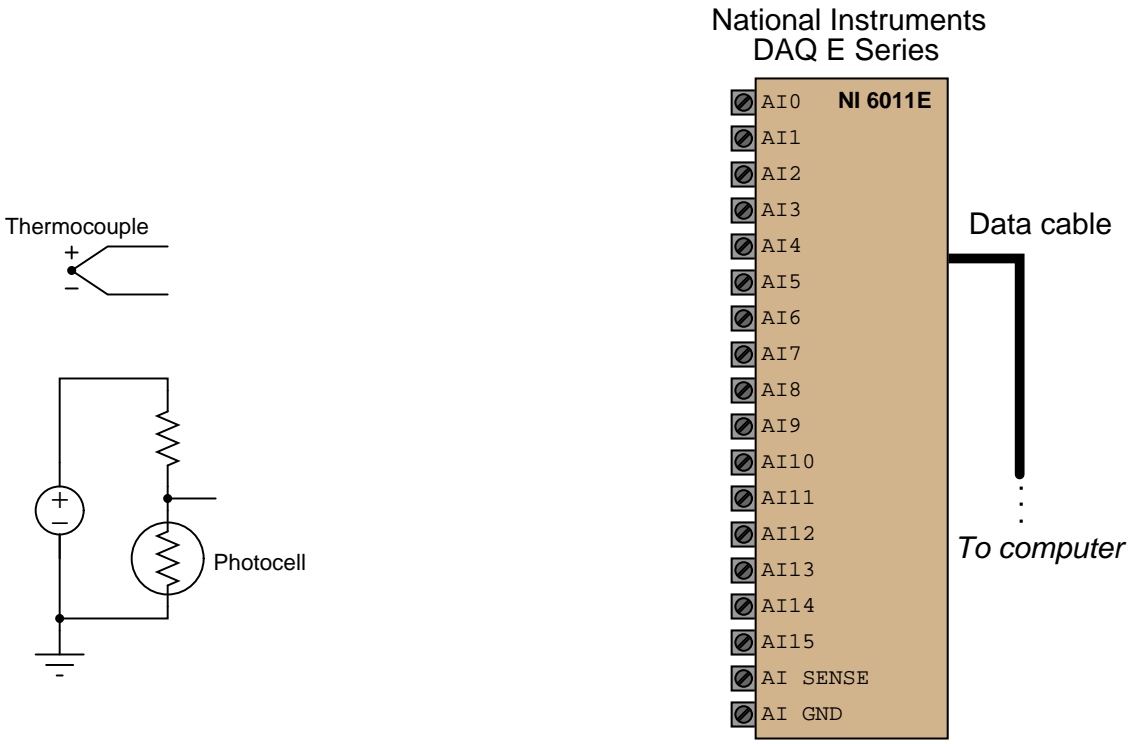

Identify suitable input terminals, proper modes, and necessary connecting wires to allow this National Instruments E-series data acquisition unit (DAQ) to sense the two voltage sources shown:

The available modes for the input channels are RSE, NRSE, and DIFF:

Channel	Mode	First terminal	Second terminal
0			
1			

file i01686

Question 42

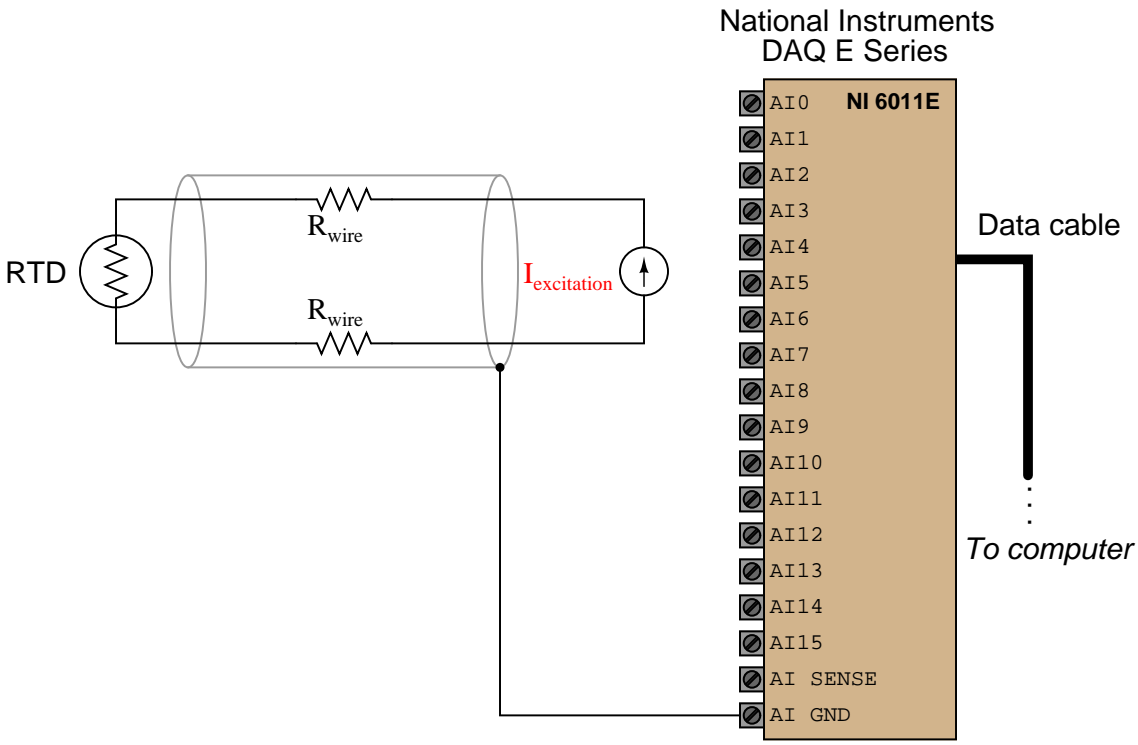

Here, a temperature sensor called an *RTD* is used to translate ambient temperature into a proportional resistance. This in turn is converted into a proportional voltage signal by a constant current fed through the RTD by the current source:

Determine how to connect the first analog input channel this DAQ to measure the RTD's voltage drop, but in such a way that voltage dropped along the cable's length will not affect the measurement. Also, determine whether this DAQ should be configured for *single-ended* or *differential* input

file i02122

Question 43

Sketch a diagram showing all wire and tube connections between a primary sensing element, transmitter, controller, and/or final control element for an hypothetical control system. The instrument models will be randomly selected by your instructor, so that no two students will have the same combination of instruments. Your task is to locate the appropriate datasheets or manuals in the Instrumentation Reference (or online) to identify the proper wire terminals to connect, then sketch a simple loop diagram showing how the appropriate terminals on each device connect to terminals on the other devices to make a functional instrument loop. For instruments with multiple data channels, the instructor will also select which channel(s) to use for your loop (e.g. a PLC analog input card with 16 channels, the instructor may select channel #5).

The instructor will assess the accuracy of your diagram when you present it along with documentation from the manufacturer showing how you identified each device's terminals and connections. Fidelity to the manufacturer's documentation is the only criterion for passing this mastery assessment.

The following lists recommend component types and models for the instructor to choose (randomly selecting one instrument from each list as applicable):

Primary Sensing Element / Switch options

- Discrete
  - → Mechanical limit switch with form-C contacts
  - → Mechanical process switch with form-C contacts
  - → Inductive proximity switch, sourcing
  - → Inductive proximity switch, sinking
- Pressure
  - → Gauge pressure with single-block and bleed valves
  - → Gauge pressure with double-block and bleed valves
  - → Differential pressure with 3-valve manifold
  - → Differential pressure with 5-valve manifold
- Level
  - → Rosemount 2120 vibrating fork level switch with relay output
  - → Rosemount 2120 vibrating fork level switch with PNP output
- Temperature
  - → Thermocouple
  - → 2-wire RTD
  - → 3-wire RTD
  - → 4-wire RTD
- Flow
  - → Orifice plate with isolation valves
  - → Turbine with pick-off coil
- Analytical
  - → Glass pH probe
  - → Conductivity probe

Analog output transmitter options

- Pressure
  - → Rosemount 1151 Alphaline (analog)
  - → Rosemount 1151 HART (digital)
  - → Rosemount 3051 HART (digital)
  - → Yokogawa DPharp EJX110A
  - → Yokogawa DPharp EJX910
  - → Honeywell ST3000
- Level
  - → Rosemount APEX non-contact radar
  - → Rosemount 3300 guided-wave radar
  - → Rosemount 5300 guided-wave radar
- Temperature
  - → Rosemount 444
  - → Rosemount 644
  - → Rosemount 3044
  - → Rosemount 3144
  - → Foxboro RTT15
  - → Foxboro RTT30
  - → Moore Industries SPT with sourcing (4-wire) 4-20 mA output
  - → Moore Industries SPT with sinking (2-wire) 4-20 mA output
  - → Moore Industries TRX
  - → Moore Industries TDY
- Flow
  - → Foxboro CFT50 coriolis
- Analytical
  - → Rosemount 5081-P (pH)
  - → Daniel 700 gas chromatograph (4 analog output channels)
  - → Foxboro 876PH (pH/ORP/ISE)

Controller options – single-loop and DCS

- Siemens 352P single-loop
- Siemens 353 four-loop
- Siemens 353R multi-loop
  - → Input module: IO-4TC (4-channel analog thermocouple)
  - → Input module: IO-4RT (4-channel analog RTD)
  - → Input module: IO-8AI-2 (8-channel analog current)
  - → Input module: IO-8AI-V (8-channel analog voltage)
  - → Input module: IO-8DI24DMN (8-channel discrete DC)
  - → Input module: IO-8DI24DSI (8-channel discrete DC)
  - → Input module: IO-8DI115AMN (8-channel discrete AC)
  - → Input module: IO-8DI115ASI (8-channel discrete AC)
  - → Output module: IO-8AO (8-channel analog current)
  - → Output module: IO-8DO60DMN (8-channel discrete DC)
  - → Output module: IO-8DO60DEI (8-channel discrete DC)
- Foxboro 762CNA dual-loop
- Foxboro 716C single-loop
- Foxboro 718TC single-loop
- Moore Industries 535 single-loop
- Honeywell UDC2300 single-loop
- Honeywell UDC3500 single-loop
- Emerson ROC800 SCADA/RTU
  - → AI-12 analog input module
  - → RTD input module
  - → AO analog output module
- Emerson DeltaV DCS with M-series I/O cards
  - → Input module: M Series 2, DI 8-channel 24 VDC dry contact
  - → Input module: M Series 2, DI 8-channel 24 VDC isolated
  - → Input module: M Series 2, DI 8-channel 120 VAC dry contact
  - → Input module: M Series 2, DI 8-channel 120 VAC isolated
  - → Input module: M Series 2, AI 8-channel 4-20 mA
  - → Input module: M Series 2, AI 8-channel 1-5 VDC
  - → Input module: M Series 2, AI RTD, ohms
  - → Input module: M Series 2, AI thermocouple, mV
  - → Output module: M Series 2, DO 8-channel 24 VDC, high-side
  - → Output module: M Series 2, DO 8-channel 24 VDC, isolated
  - → Output module: M Series 2, DO 8-channel 120/230 VAC, high-side
  - → Output module: M Series 2, DO 8-channel 120/230 VAC, isolated
  - → Output module: M Series 2, AO 8-channel 4-20 mA
- Honeywell Experion DCS with 2MLF-series I/O cards
  - → Input module: 2MLF-AC8A, 8-channel 4-20 mA
  - → Input module: 2MLF-AV8A, 8-channel 0-10 volt
  - → Input module: 2MLF-RD4A, 4-channel RTD
  - → Output module: 2MLF-DC4A, 4-channel 4-20 mA

Controller options – PLC

- Automation Direct "CLICK" I/O cards
  - → Input module: C0-08ND3 (8-channel DC)
  - → Input module: C0-08NE3 (8-channel AC/DC)
  - → Input module: C0-08NA (8-channel AC)
  - → Output module: C0-08TD1 (8-channel DC sinking)
  - → Output module: C0-08TD2 (8-channel DC sourcing)
  - → Output module: C0-08TA (8-channel AC)
  - → Output module: C0-04TRS (4-channel relay)
- Siemens S7-300 I/O cards
  - → Input module: DI 32 x AC 120 V (6ES7321-1EL00-0AA0)
  - → Input module: DI 32 x DC 24 V (6ES7321-1BL00-0AA0)
  - → Input module: DI 16 x DC 24 V (6ES7321-1BH50-0AA0)
  - → Input module: DI 16 x DC 48-125 V (6ES7321-1CH20-0AA0)
  - → Input module: AI 8 x 16 bit (6ES7331-7NF00-0AB0)
  - → Output module: DO 32 x AC 120/230 V/1A (6ES7322-1FL00-0AA0)
  - → Output module: DO 16 x DC 24 V/0.5A (6ES7322-1BH01-0AA0)
  - → Output module: DO 16 x Rel (6ES7322-1HH01-0AA0)
  - → Output module: AO 8 x 12 bit (6ES7332-5HF00-0AB0)
- Rockwell (Allen-Bradley) ControlLogix 5000 I/O cards
  - → Input module: 1756-IA16 (16-channel discrete 120 VAC)
  - → Input module: 1756-IB16 (16-channel discrete 24 VDC)
  - → Input module: 1756-IF6CIS (6-channel analog current)
  - → Input module: 1756-IF6I (6-channel analog isolated voltage/current)
  - → Input module: 1756-IF8 (8-channel analog differential voltage/current)
  - → Input module: 1756-IR6I (6-channel analog RTD)
  - → Input module: 1756-IT6I (6-channel analog thermocouple)
  - → Output module: 1756-OA8 (8-channel discrete 120 VAC)
  - → Output module: 1756-OB8 (8-channel discrete 24 VDC)
  - → Output module: 1756-OW16I (16-channel discrete relay)
  - → Output module: 1756-OF8 (8-channel analog voltage/current)
  - → Output module: 1756-OF6CI (8-channel analog current)

Final Control Element options

- Pneumatic control valve positioners
  - → Fisher 3582i positioner (4-20 mA input)
  - → Fisher DVC6000 positioner (4-20 mA input)
- Electrically actuated valves (MOV)
  - → Limitorque actuator with Modutronic-20 II controller (4-20 mA input)
  - → Rotork AQ with Folomatic controller (4-20 mA input)
- Electric solenoid valve (generic 24 VDC coil)
- Electric solenoid valve (generic 120 VAC coil)
- AC motor drives (VFD)
  - → Rockwell PowerFlex 4 (4-20 mA input)
  - → Rockwell PowerFlex 4 (discrete "run" input in SNK mode)
  - → Rockwell PowerFlex 4 (discrete "run" input in SRC mode)
  - → Automation Direct GS1 (4-20 mA input)
  - → Automation Direct GS1 (discrete "forward" input)

file i02599

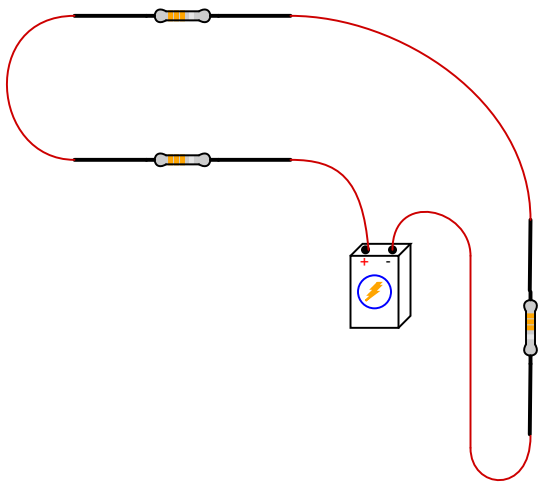

Answer 1

Bear in mind that this is not the *only* possible circuit solution!

Challenge yourself by designing a different circuit to meet the same criteria!

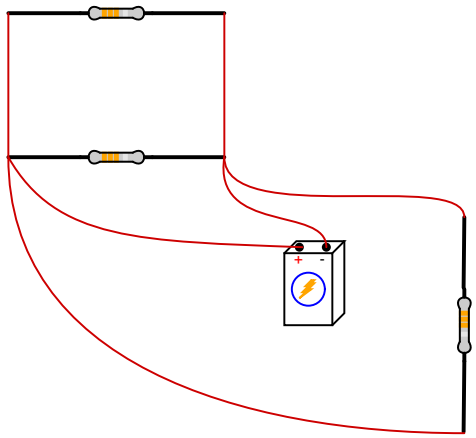

Answer 2

Bear in mind that this is not the *only* possible circuit solution!

Challenge yourself by designing a different circuit to meet the same criteria!

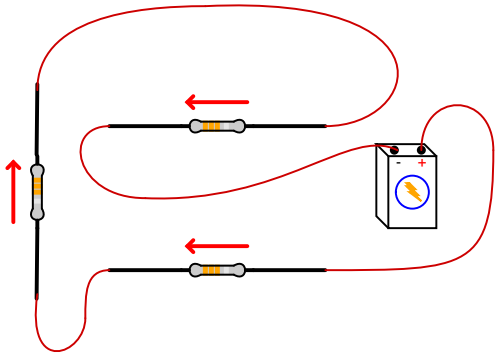

Answer 3

Bear in mind that this is not the *only* possible circuit solution:

Challenge yourself by designing a different circuit to meet the same criteria!

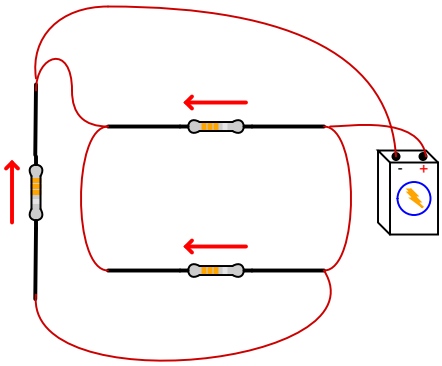

Answer 4

Bear in mind that this is not the *only* possible circuit solution:

Challenge yourself by designing a different circuit to meet the same criteria!

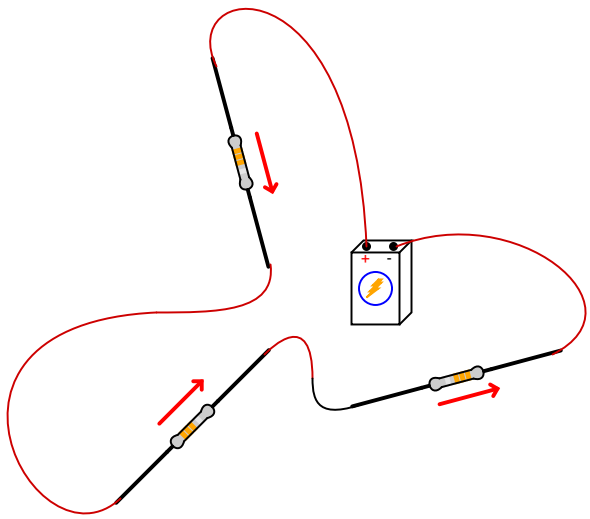

Answer 5

Bear in mind that this is not the *only* possible circuit solution:

Challenge yourself by designing a different circuit to meet the same criteria!

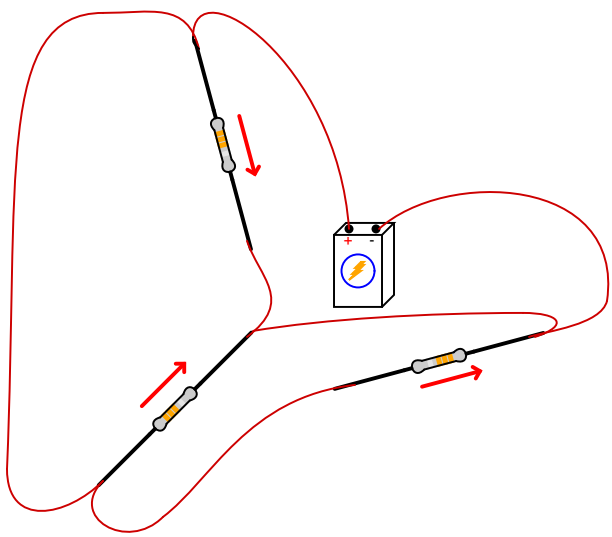

Answer 6

Bear in mind that this is not the *only* possible circuit solution:

Challenge yourself by designing a different circuit to meet the same criteria!

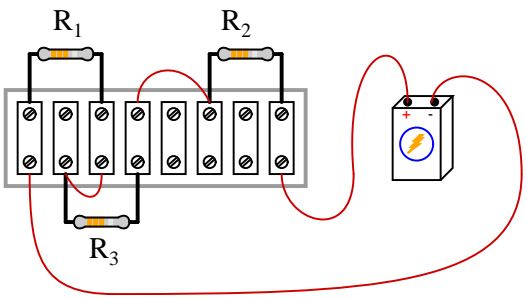

Answer 7

Bear in mind that this is not the *only* possible circuit solution:

Challenge yourself by designing a different circuit to meet the same criteria!

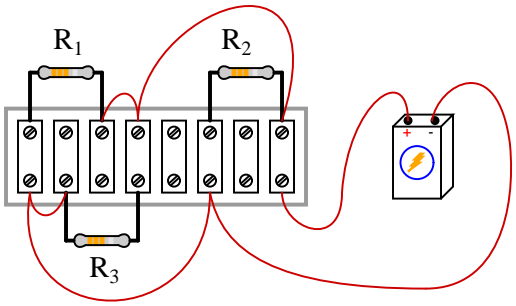

Answer 8

Bear in mind that this is not the *only* possible circuit solution:

Challenge yourself by designing a different circuit to meet the same criteria!

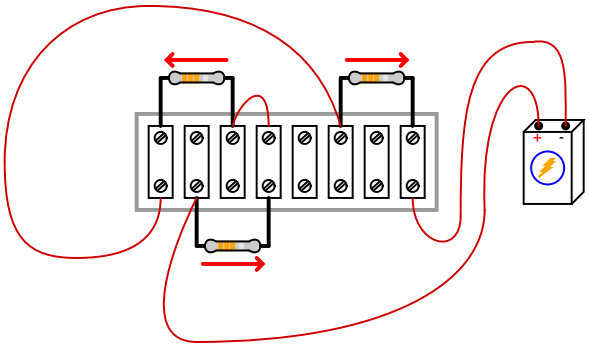

Answer 9

Bear in mind that this is not the *only* possible circuit solution:

Challenge yourself by designing a different circuit to meet the same criteria!

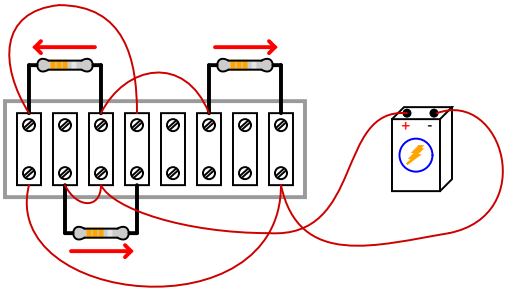

Answer 10

Bear in mind that this is not the *only* possible circuit solution:

Challenge yourself by designing a different circuit to meet the same criteria!

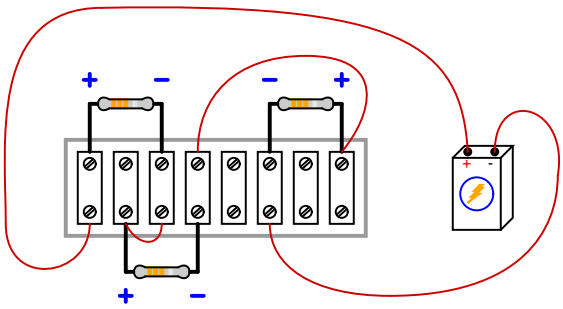

Answer 11

Bear in mind that this is not the *only* possible circuit solution:

Challenge yourself by designing a different circuit to meet the same criteria!

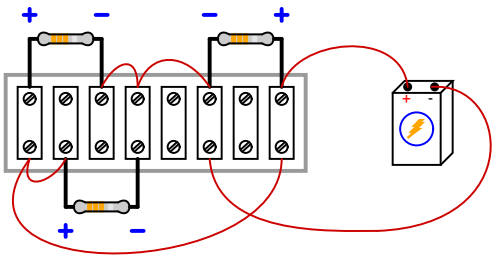

Answer 12

Bear in mind that this is not the *only* possible circuit solution:

Challenge yourself by designing a different circuit to meet the same criteria!

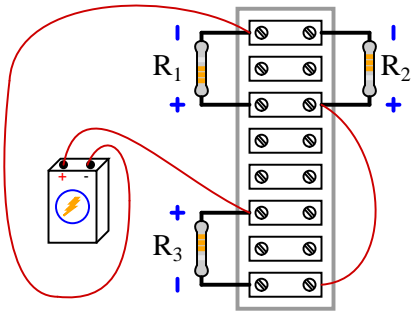

Answer 13

Bear in mind that this is not the *only* possible circuit solution:

Challenge yourself by designing a different circuit to meet the same criteria!

Answer 14

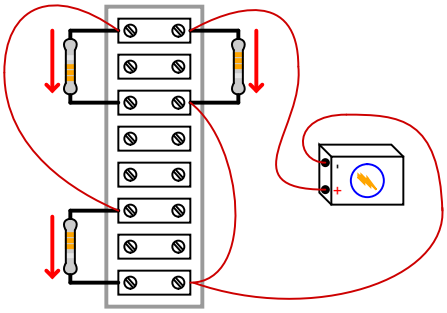

Answer 15

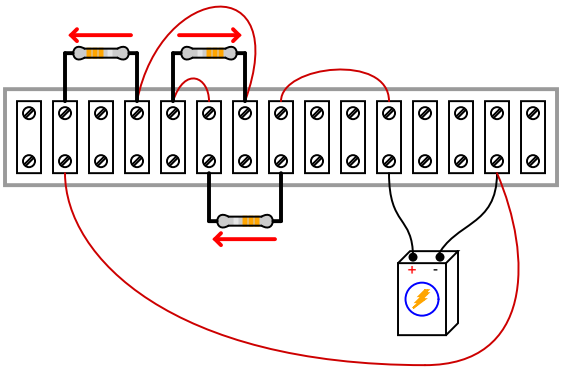

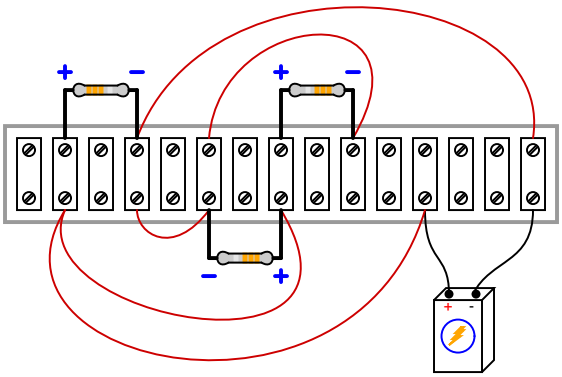

Answer 16

Bear in mind that this is not the *only* possible circuit solution:

Challenge yourself by designing a different circuit to meet the same criteria!

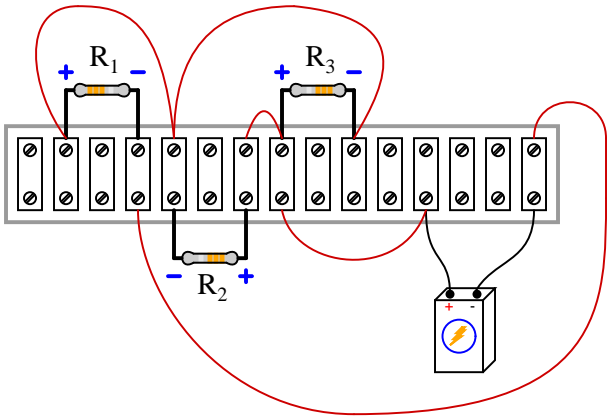

Answer 17

Bear in mind that this is not the *only* possible circuit solution:

Challenge yourself by designing a different circuit to meet the same criteria!

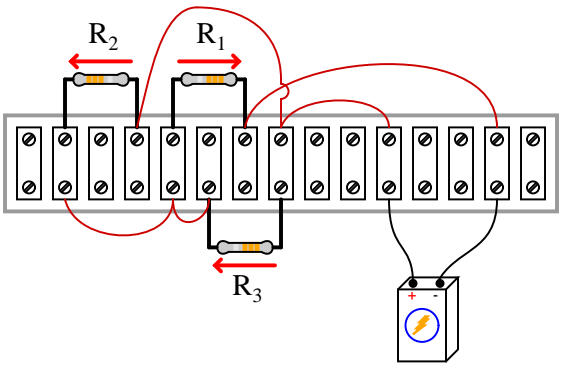

Answer 18

Bear in mind that this is not the *only* possible circuit solution:

Challenge yourself by designing a different circuit to meet the same criteria!

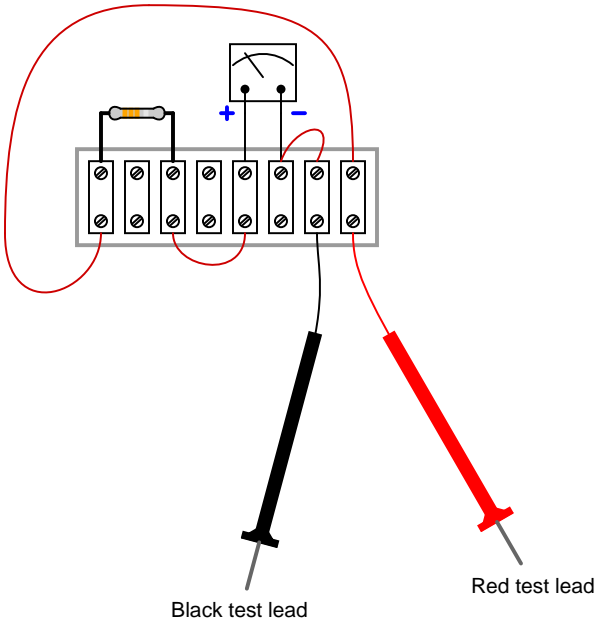

Answer 19

Bear in mind that this is not the *only* possible circuit solution:

Challenge yourself by designing a different circuit to meet the same criteria!

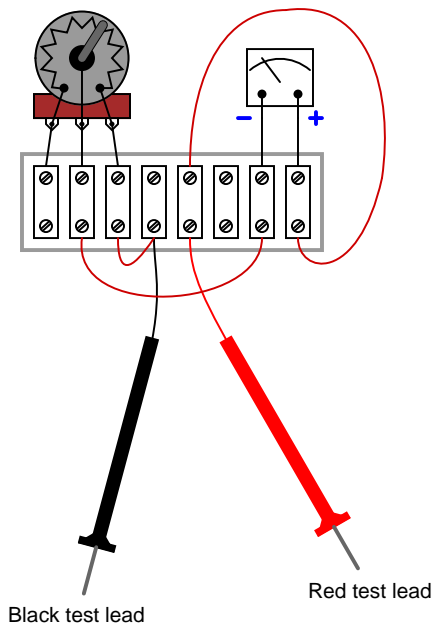

Answer 20

Bear in mind that this is not the *only* possible circuit solution:

Challenge yourself by designing a different circuit to meet the same criteria!

Answer 21

Turning the knob clockwise will *decrease* the meter's sensitivity (i.e. make the needle move *less* with the same amount of applied voltage at the test lead tips). This is due to the potentiometer's resistance increasing between the left and center terminals as the wiper sweeps clockwise on the resistive strip.

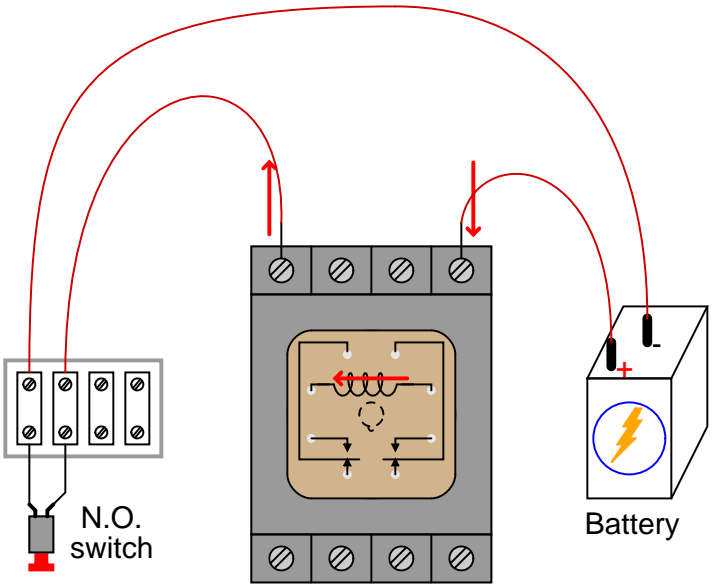

Answer 22

Bear in mind that this is not the *only* possible circuit solution:

Challenge yourself by designing a different circuit to meet the same criteria!

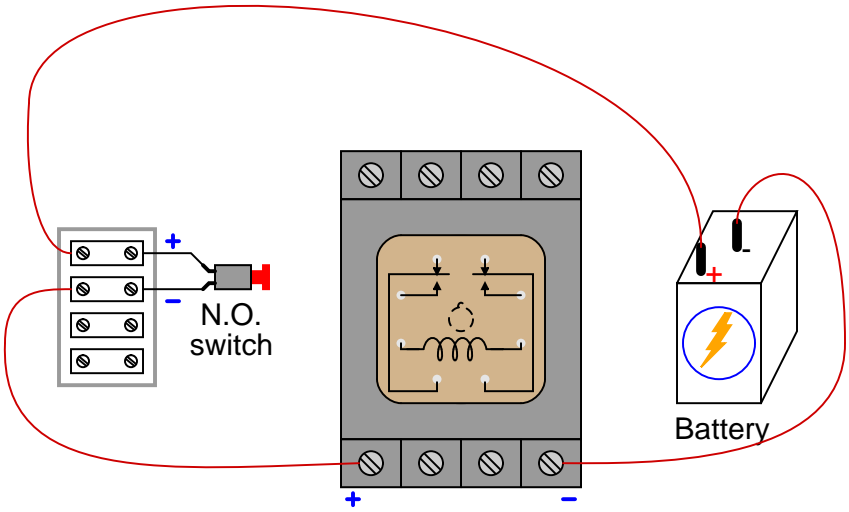

Answer 23

Bear in mind that this is not the *only* possible circuit solution:

Challenge yourself by designing a different circuit to meet the same criteria!

Answer 24

Bear in mind that this is not the *only* possible circuit solution:

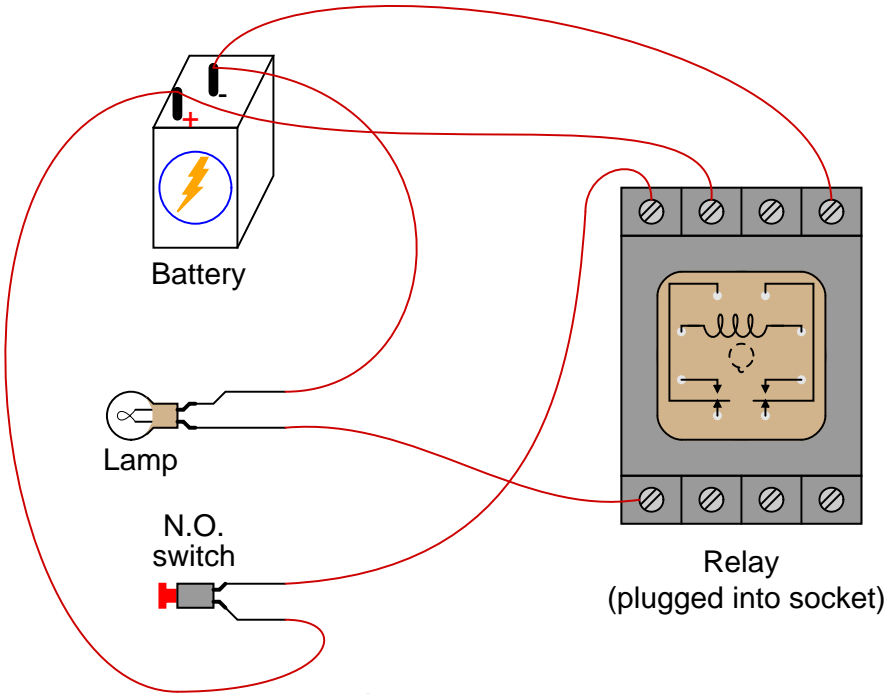

Schematic diagram

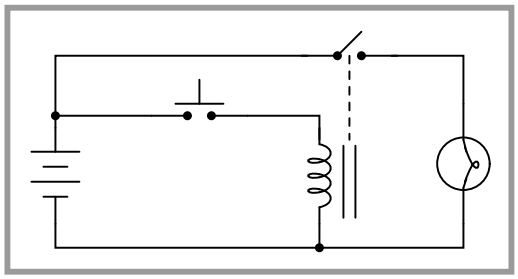

Challenge yourself by designing a different circuit to meet the same criteria!

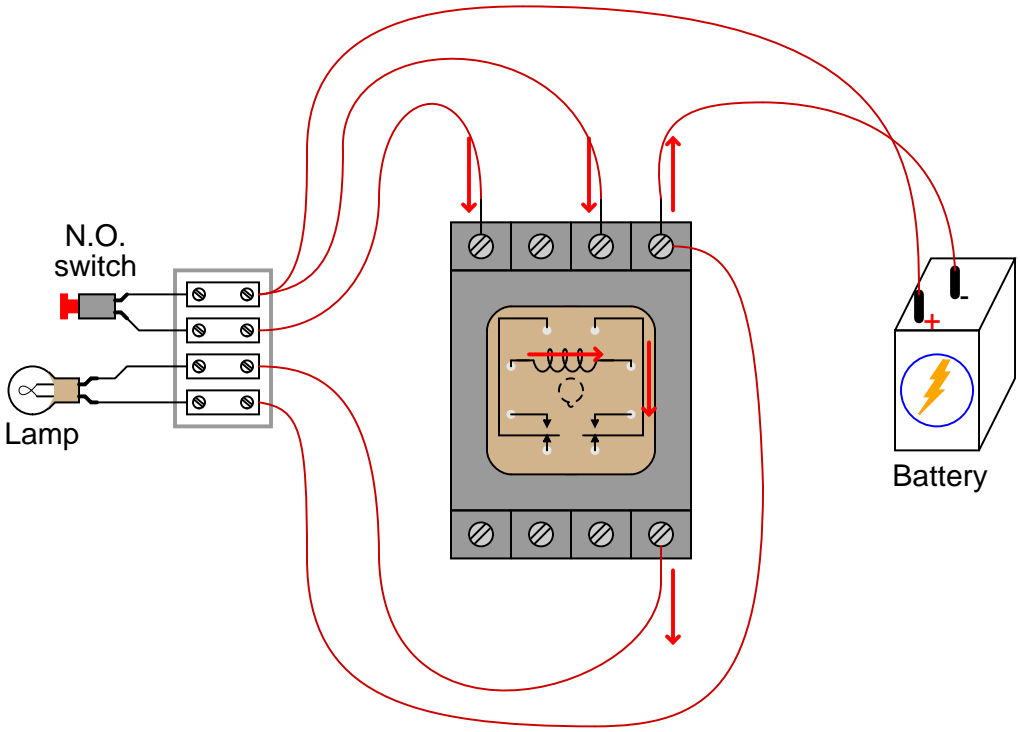

Answer 25

Bear in mind that this is not the *only* possible circuit solution:

Challenge yourself by designing a different circuit to meet the same criteria!

Answer 26

Bear in mind that this is not the *only* possible circuit solution:

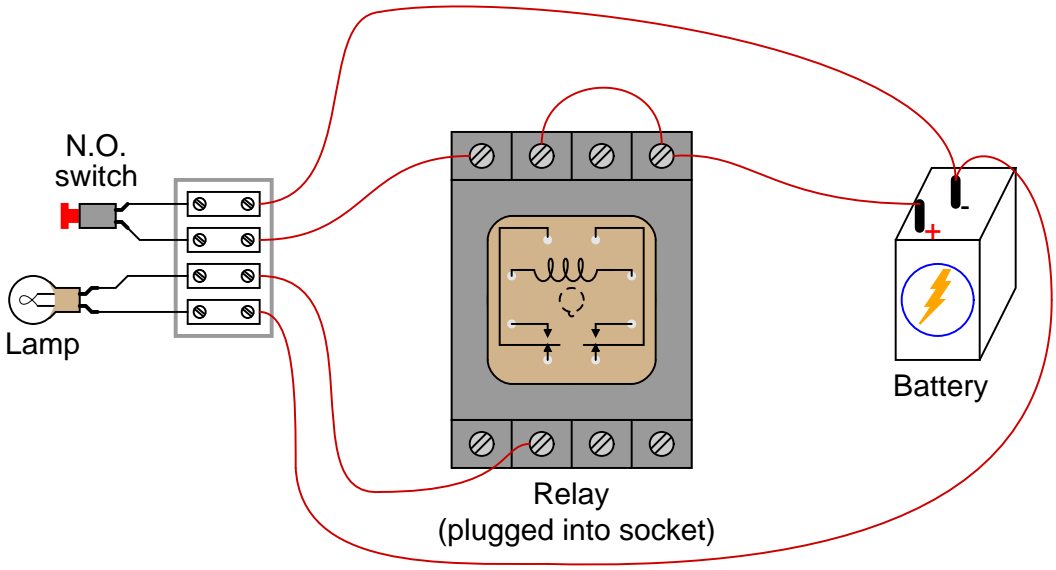

Challenge yourself by designing a different circuit to meet the same criteria!

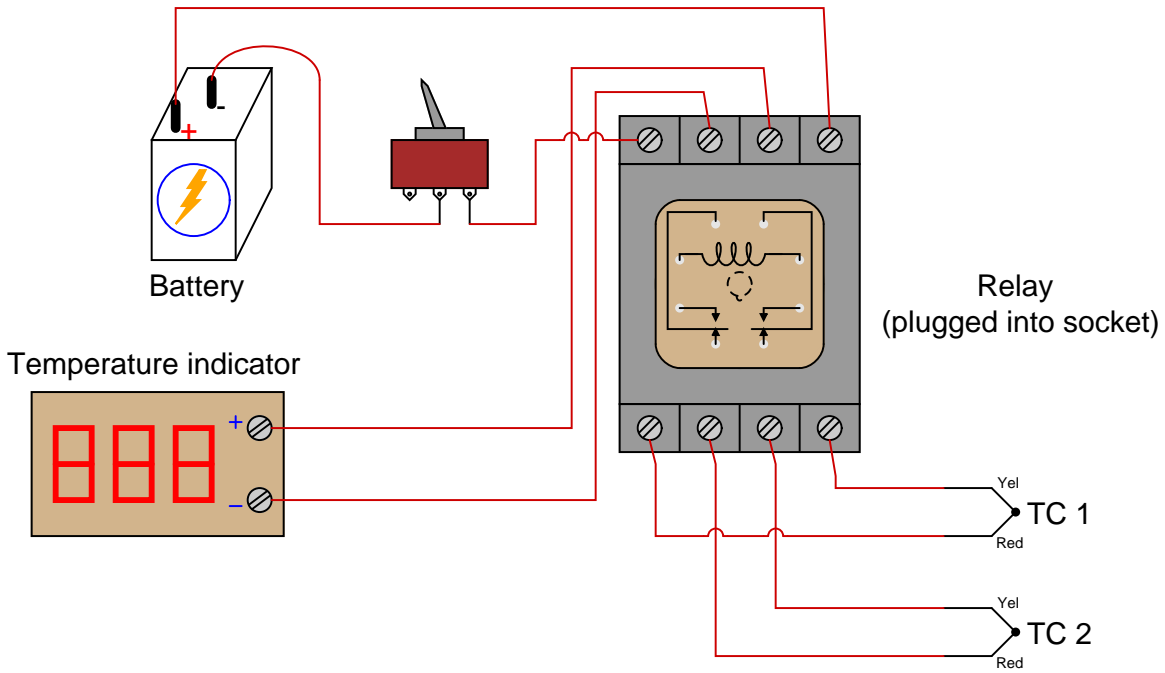

Schematic diagram

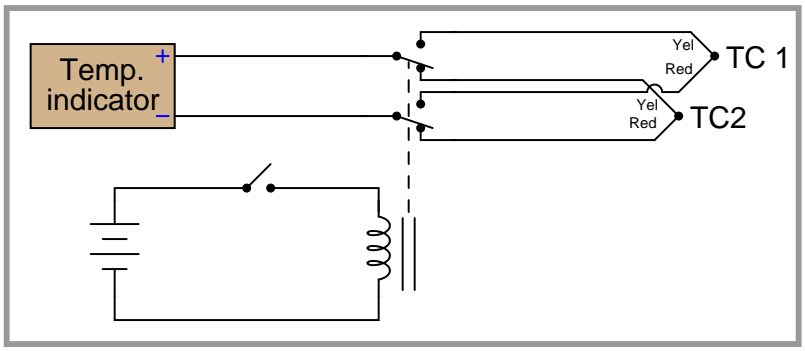

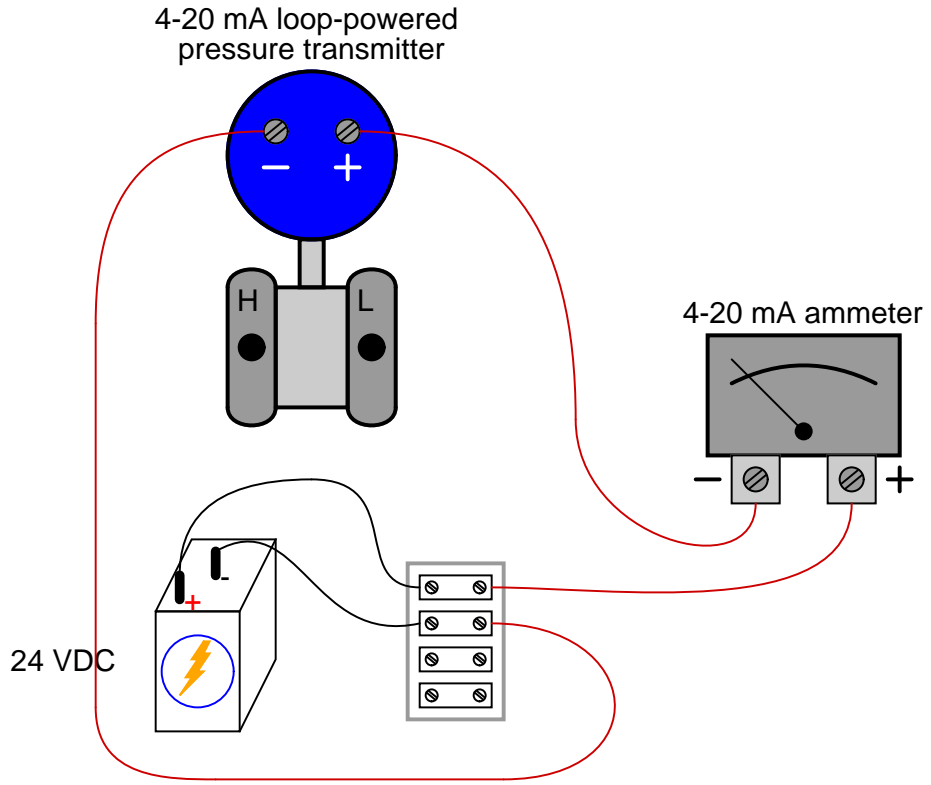

Answer 28

Bear in mind that this is not the *only* possible circuit solution:

Challenge yourself by designing a different circuit that will also work!

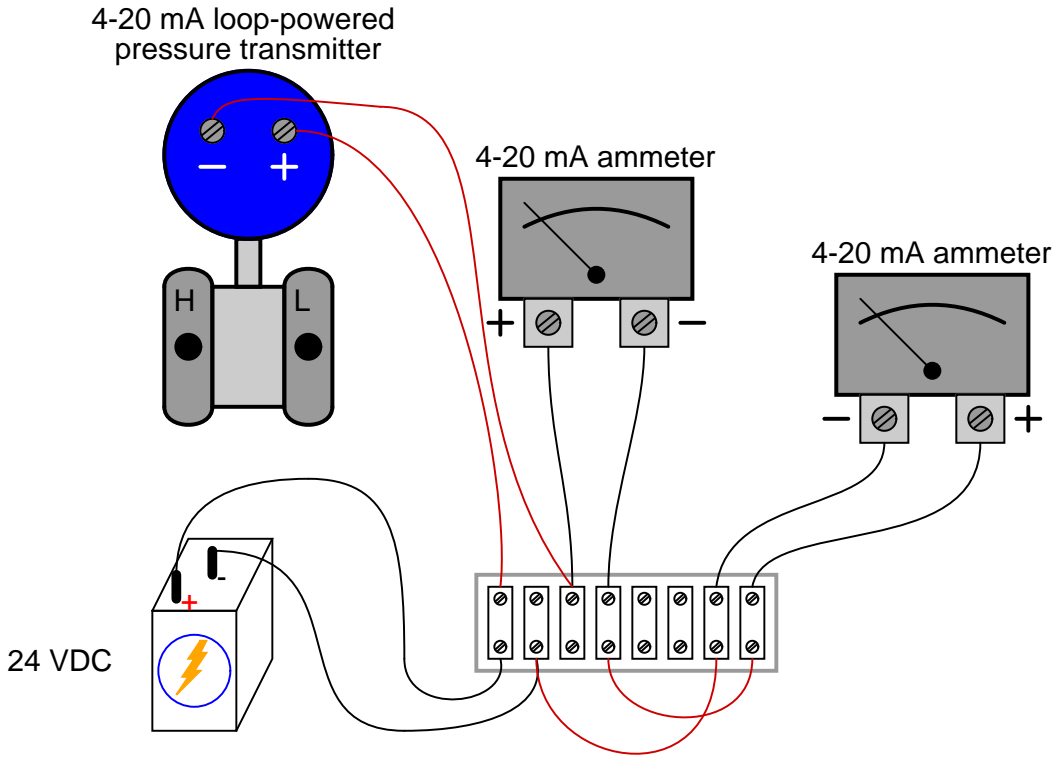

Answer 29

Bear in mind that this is not the *only* possible circuit solution:

Challenge yourself by designing a different circuit that will also work!

Answer 30

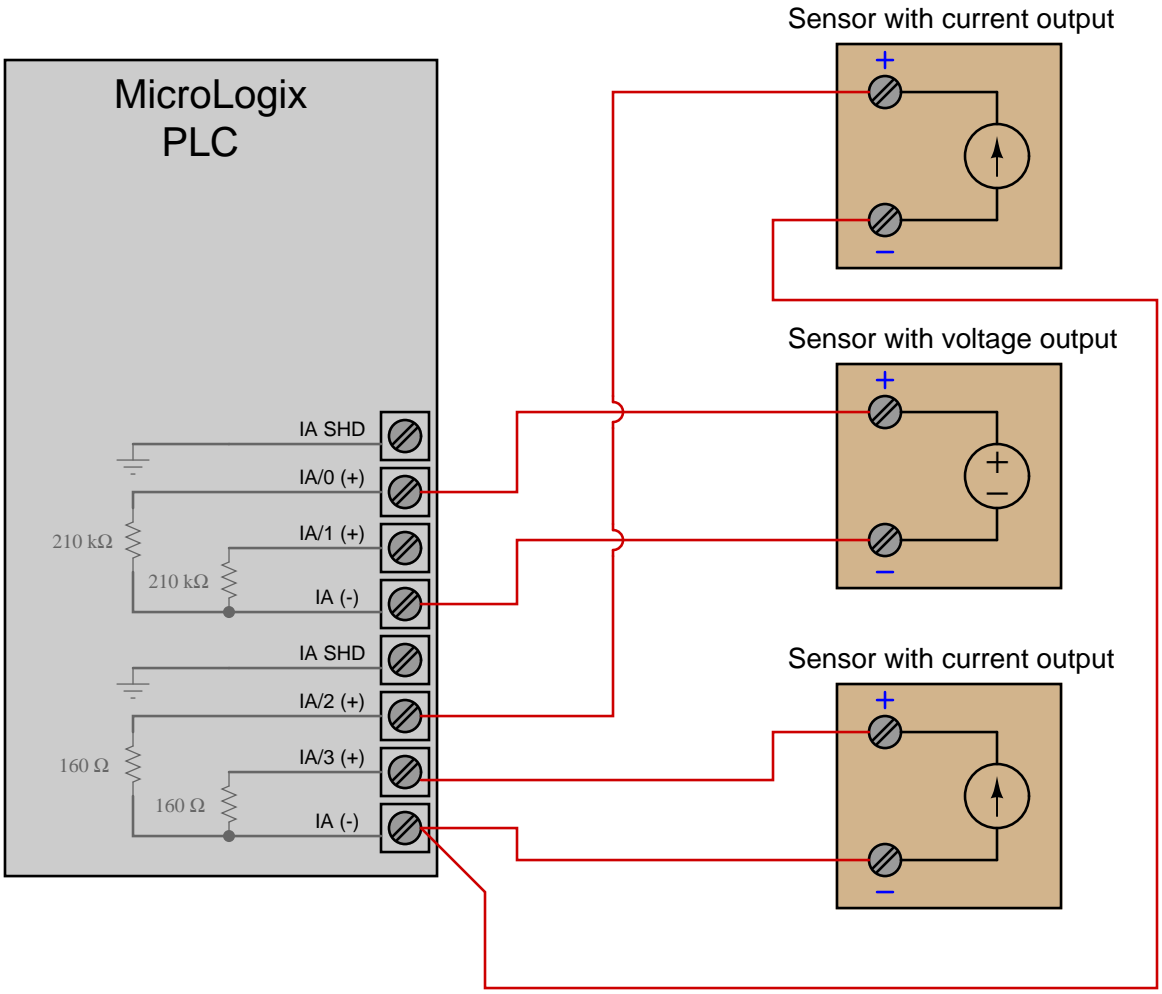

IA/0 and IA/1 are both analog *voltage* inputs. We know this because of their large input resistances (210 kΩ).

IA/2 and IA/3 are both analog *current* inputs. We know this because of their small input resistances (160 Ω).

Answer 31

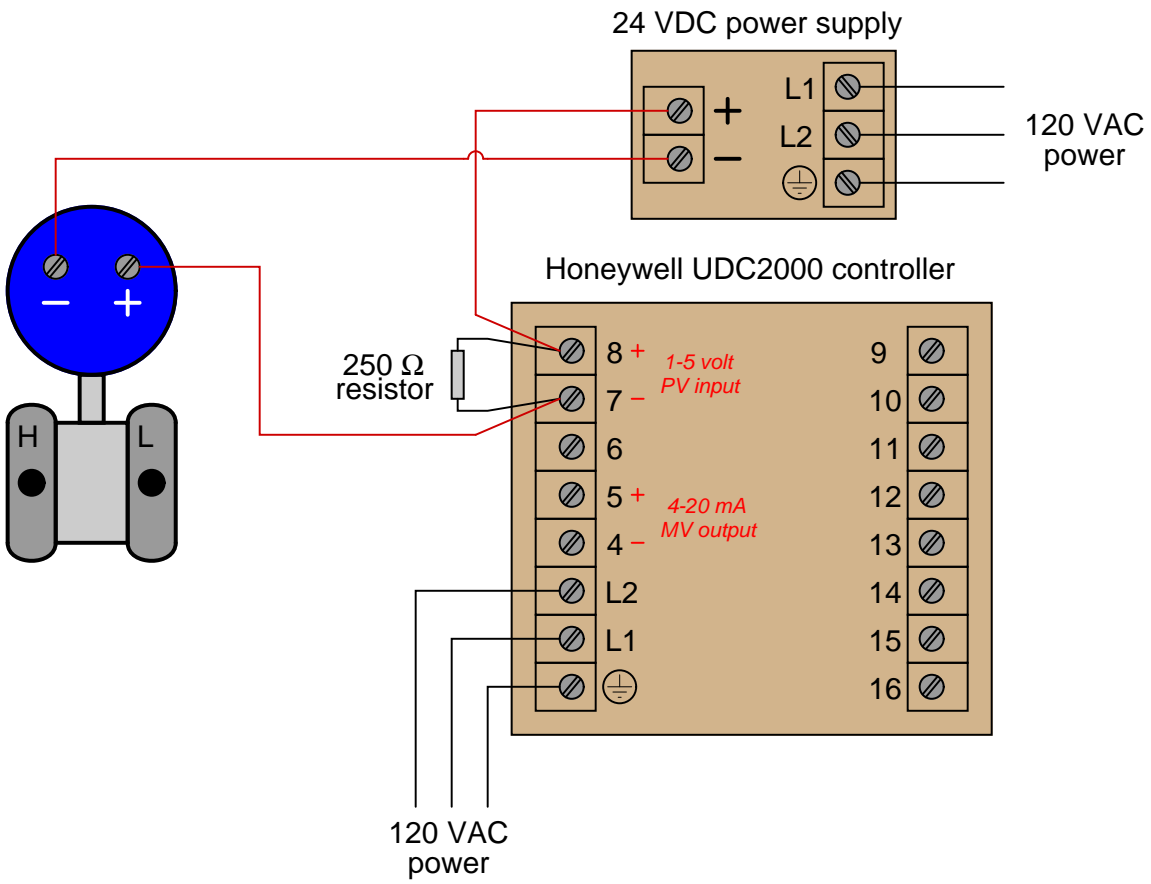

Bear in mind that this is not the *only* possible circuit solution:

Challenge yourself by designing a different circuit to meet the same criteria!

Answer 32

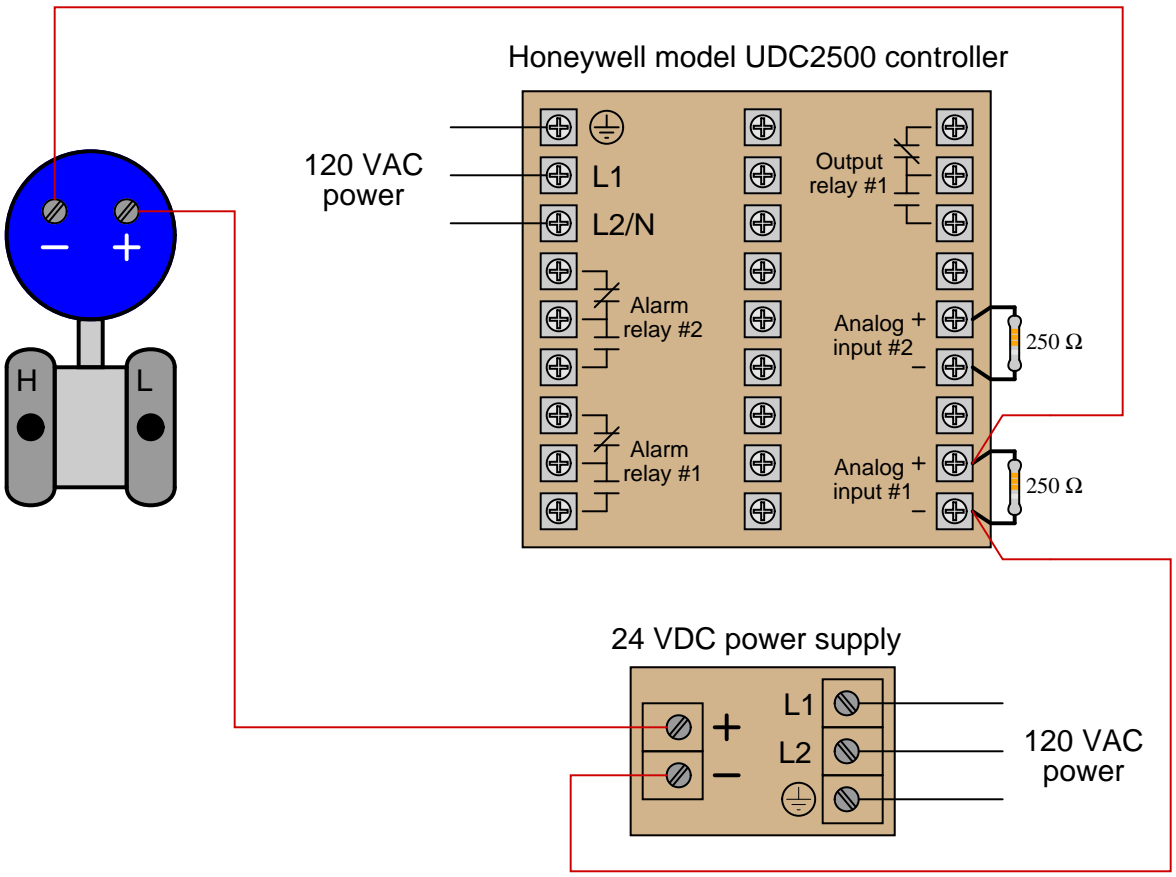

Bear in mind that this is not the *only* possible circuit solution:

Challenge yourself by designing a different circuit to meet the same criteria!

Answer 33

This is a bit of a "trick" question, because there is no need for the 24 VDC power supply. The self-powered (4-wire) level transmitter functions as a current *source* rather than a current *regulator* as would be the case if it were loop-powered (2-wire)L

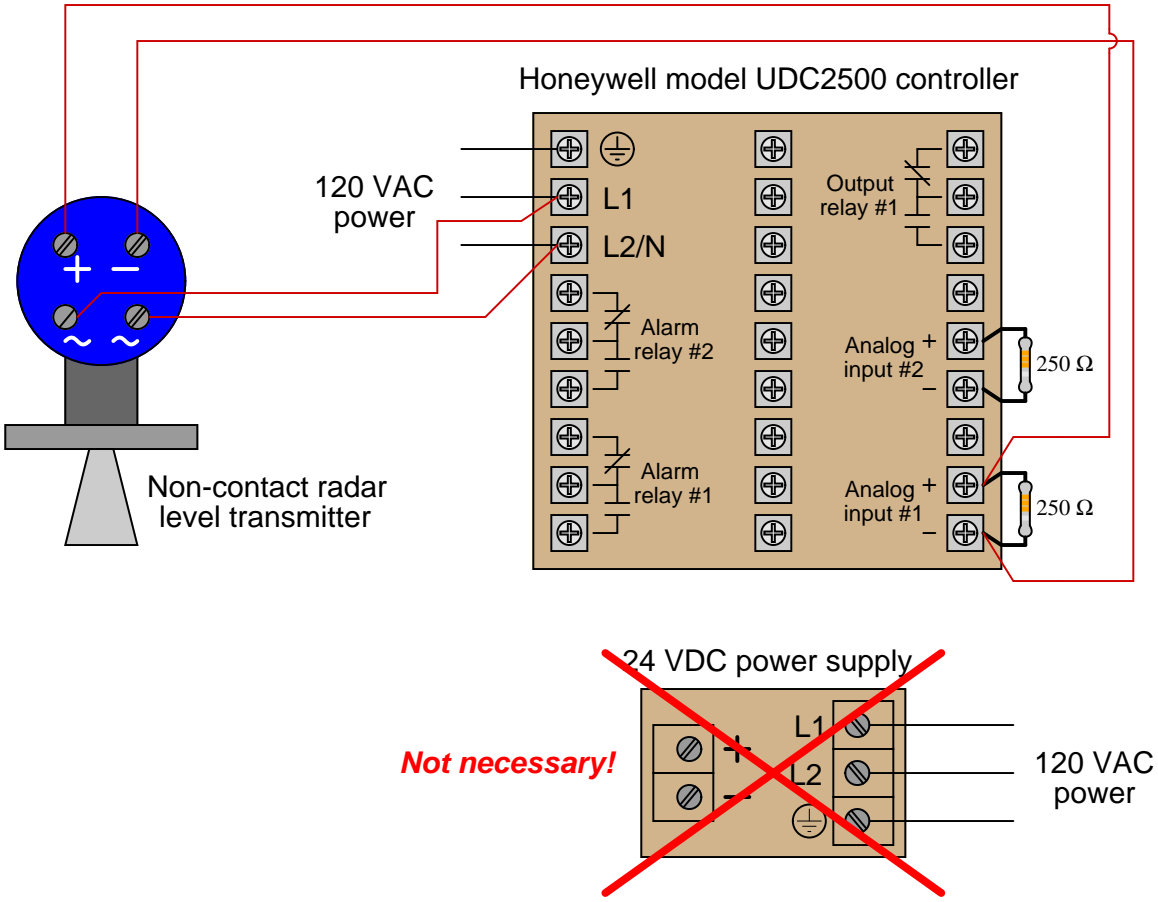

Answer 34

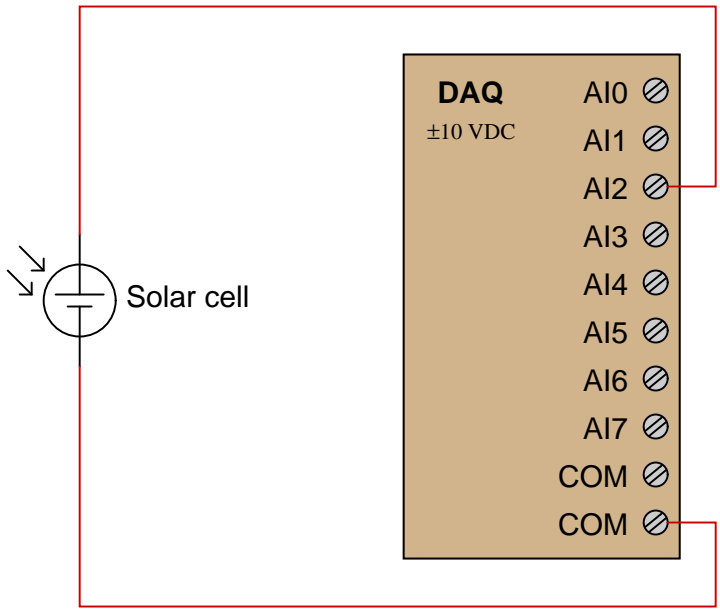

Challenge yourself by designing a different circuit to meet the same criteria!

Answer 35

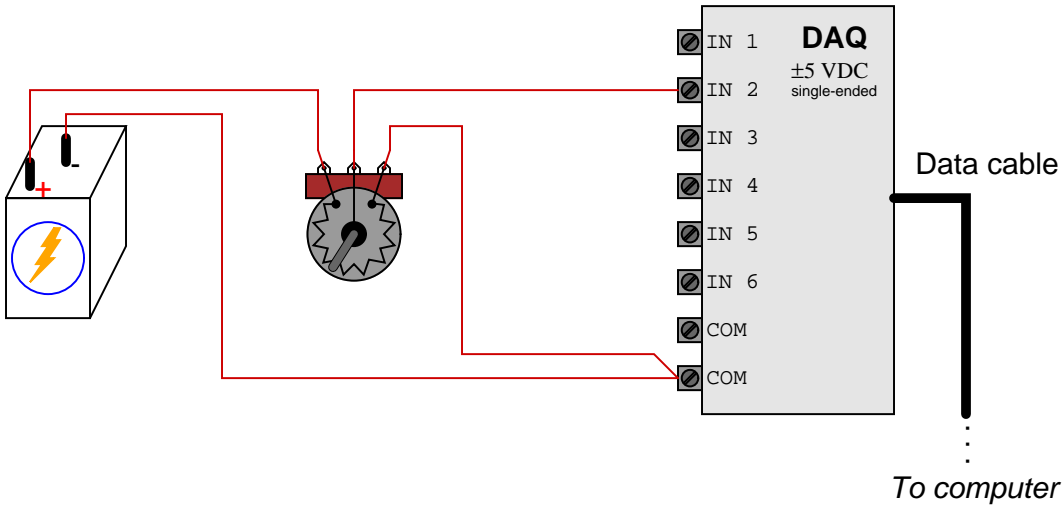

Answer 36

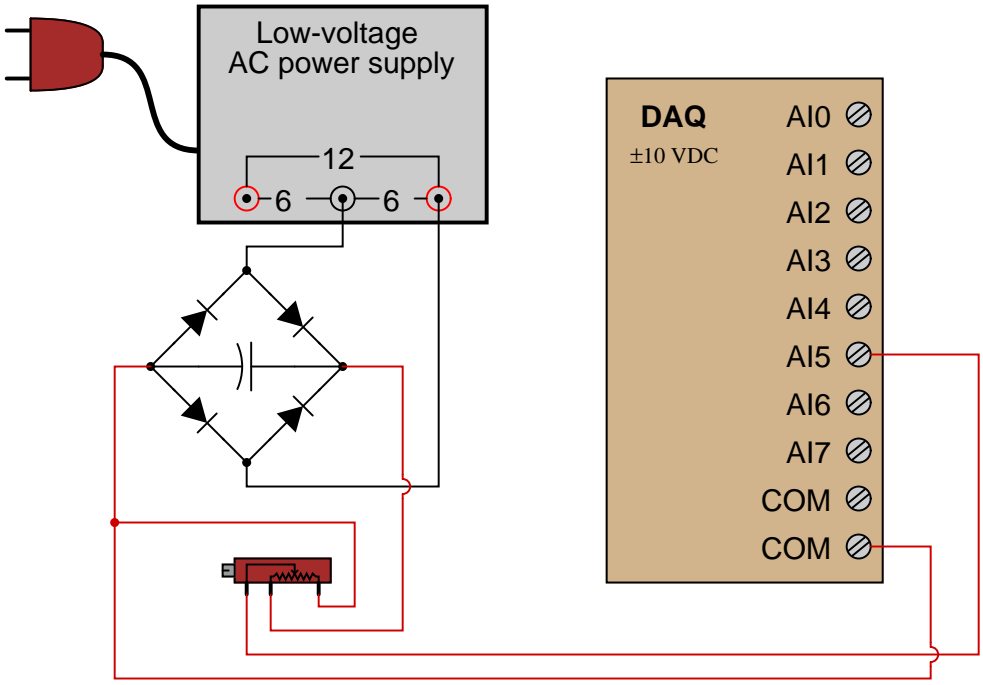

Answer 37

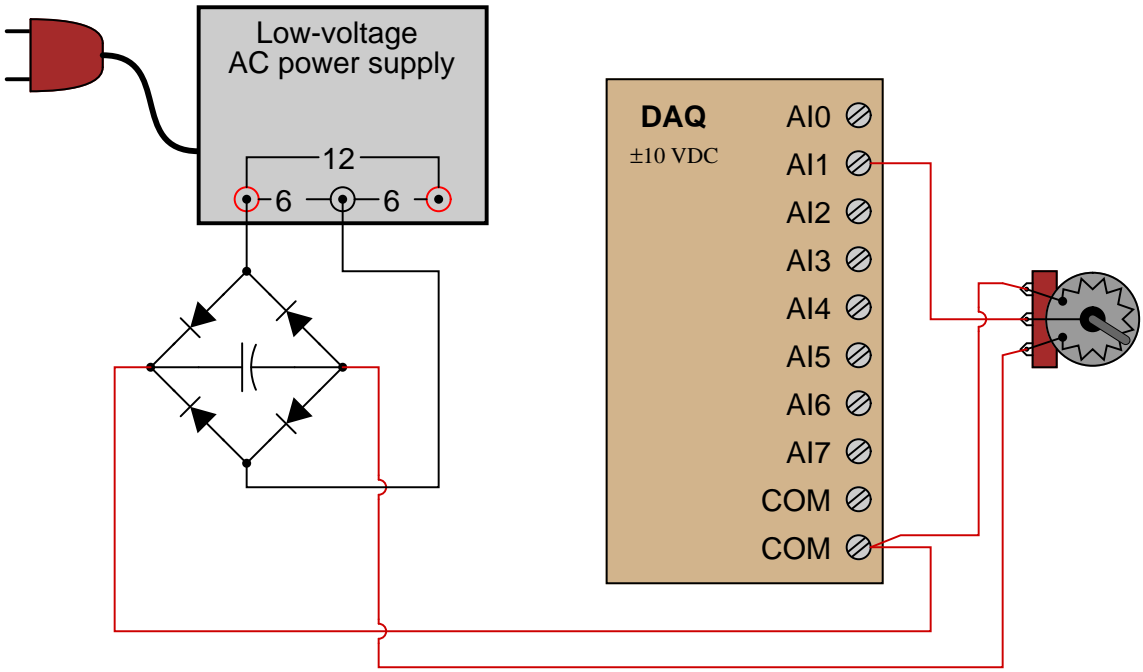

Answer 38

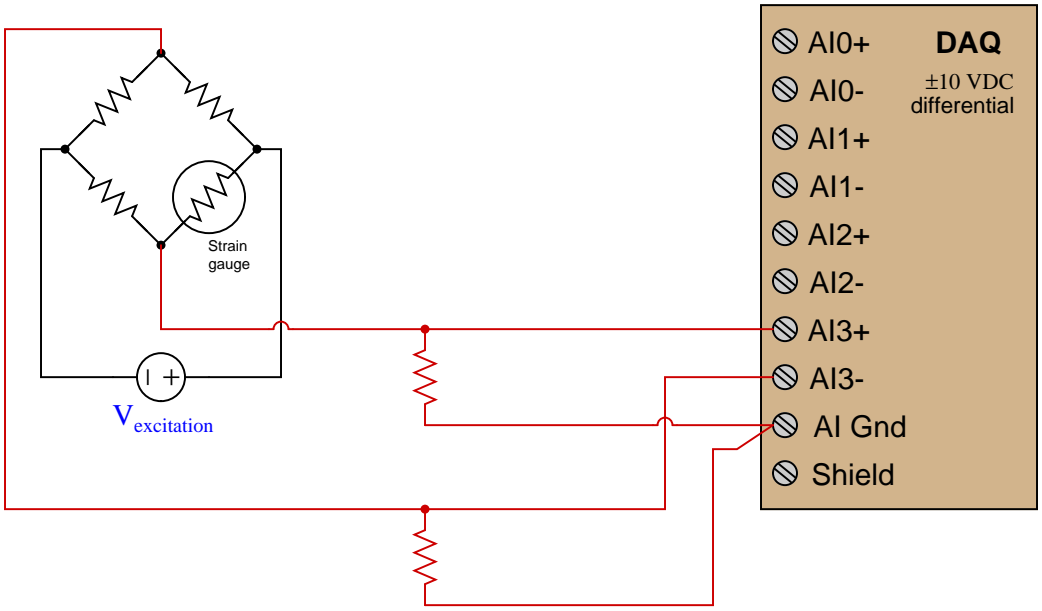

Remember that *stretching* a strain gauge causes its resistance to increase, while *compressing* a strain gauge causes its resistance to decrease:

The two resistors (typically high-value, in the hundreds of kilo-ohms or even mega-ohms) provide a path for the DAQ's input bias currents, which is essential for a differential-input amplifier such as the instrumentation amplifier circuits inside the DAQ.

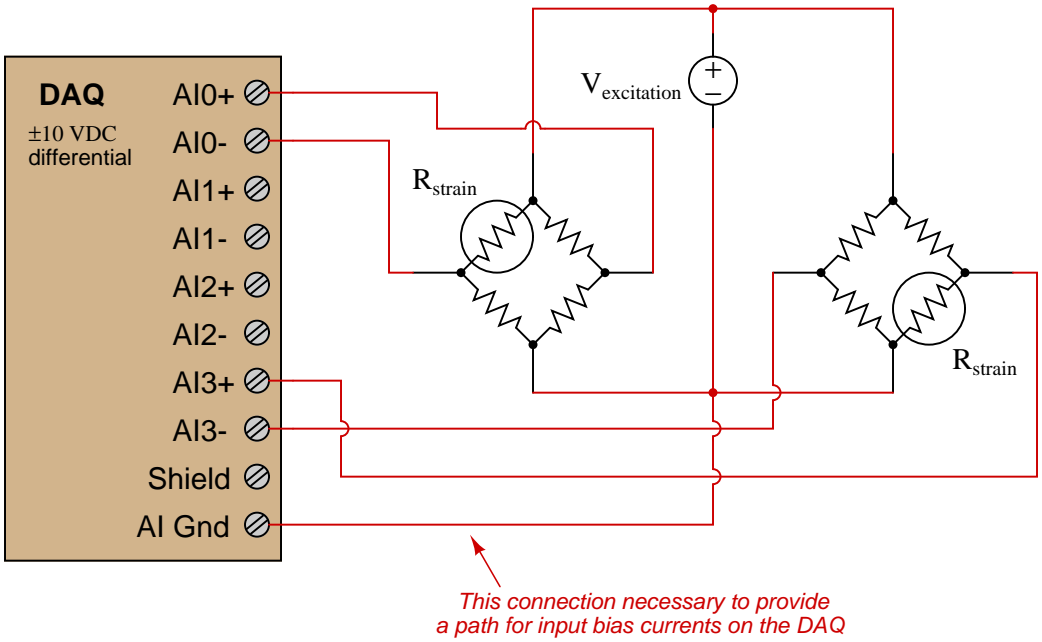

Challenge yourself by designing a different circuit to meet the same criteria!

Answer 40

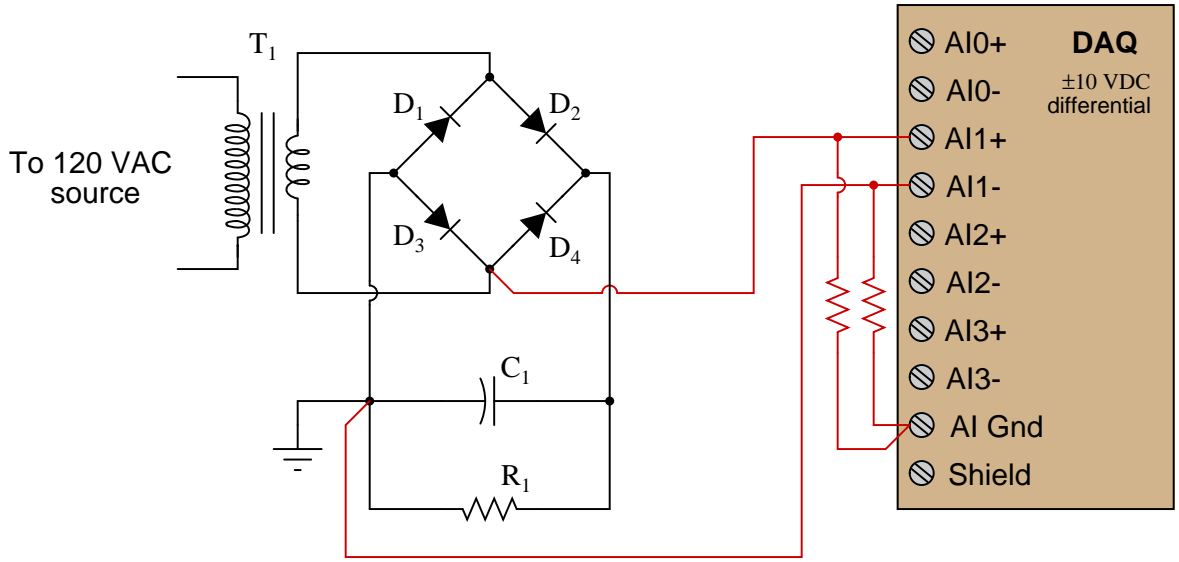

The phrase "peak inverse voltage" refers to the maximum instantaneous voltage impressed across a diode in the diode's reverse-bias (blocking) direction. Thus, the peak we wish to capture will be positive on the cathode and negative on the anode:

A simpler way to manage input bias currents on the DAQ is to simply connect one of the input terminals to the DAQ ground terminal like this (although doing so may yield results a bit less precise give the unequal bias current paths to ground):

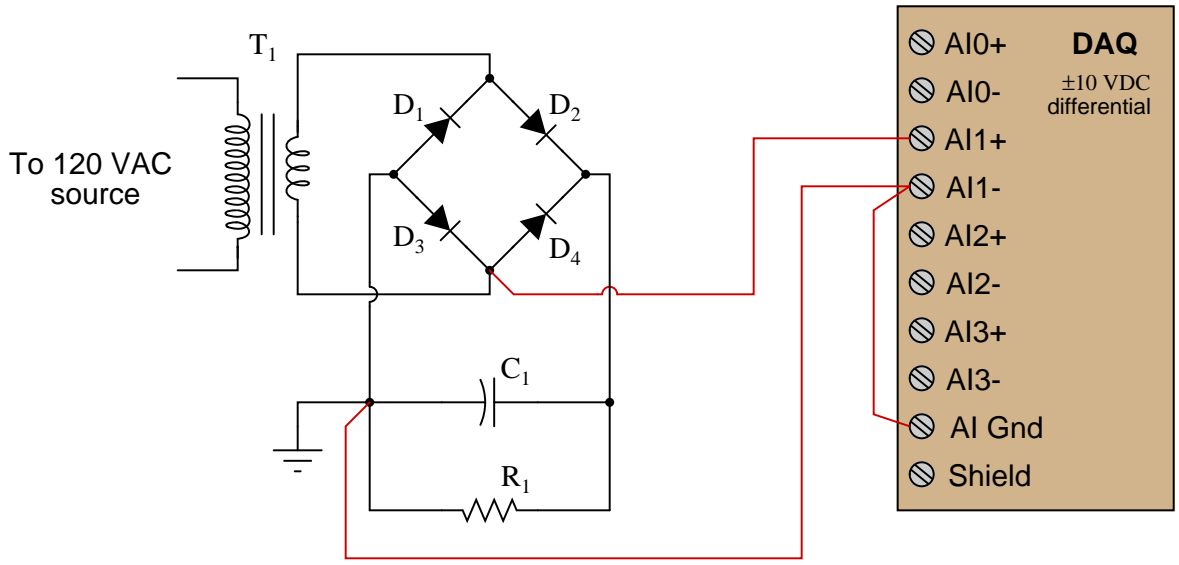

Answer 41

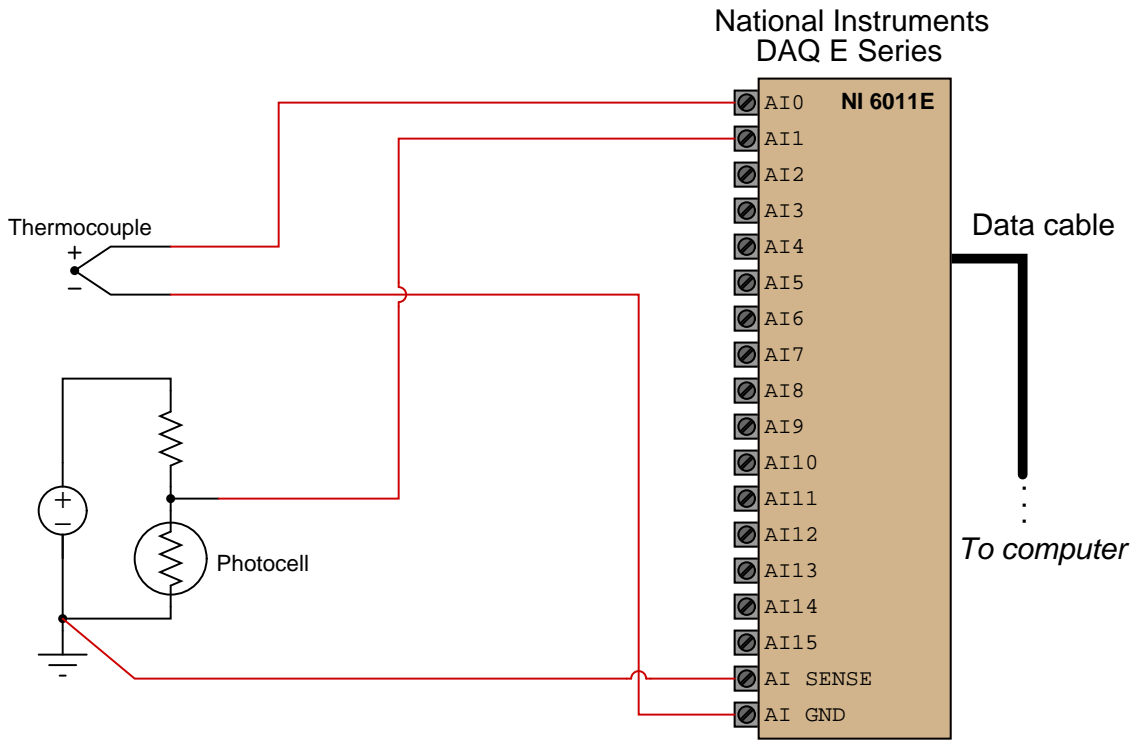

This is one possible solution:

Channel	Mode	First terminal	Second terminal
0	RSE	AI0	AI Gnd
1	NRSE	AI1	AI Sense

Answer 42

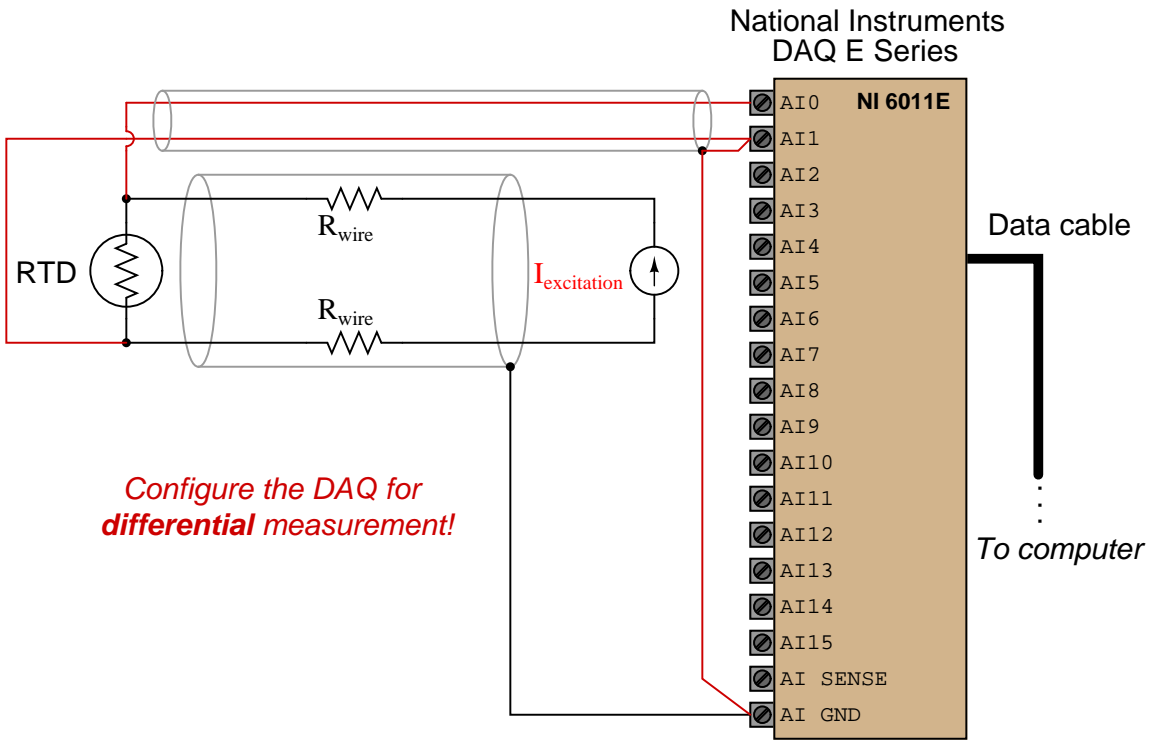

Answer 43